Measuring Jugs

1) How much water is required to fill each jug up to 750 mL?

a)

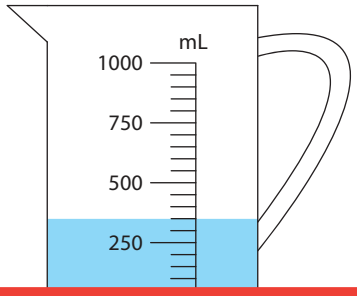

b)

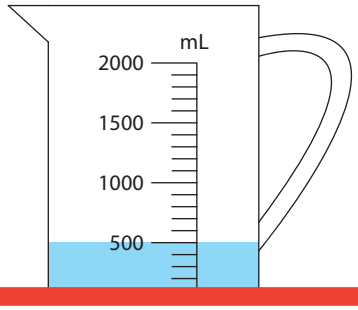

c)

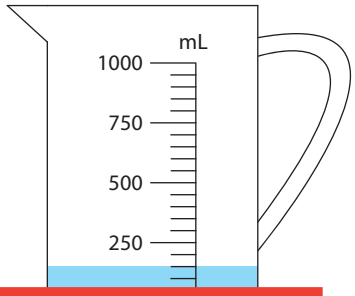

Preview

Become a member to unlock unrestricted access to both printable and online worksheets.

www.tutoringhour.com

2) Ho

a)

3) If you add 400 mL of water to each jug, what would the new reading be?

a)

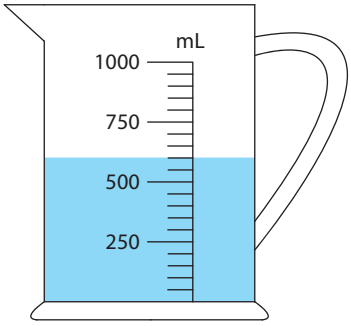

_____ mL

b)

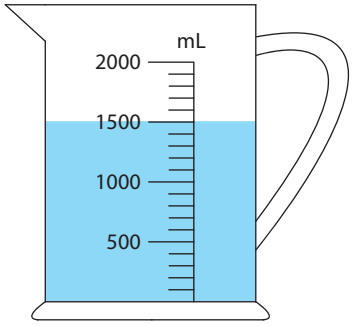

_____ mL

c)

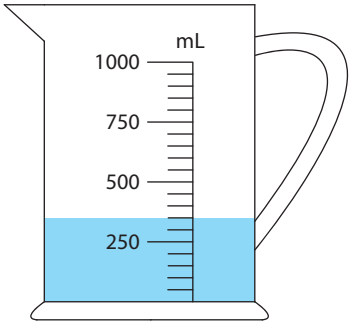

_____ mL