Measuring Capacity | Customary Units

Write the capacity of each individual container.

1)	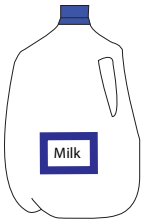 4 qt	= 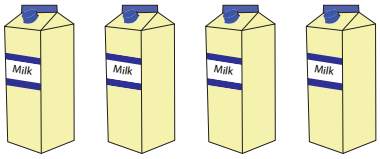	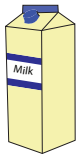 = _____ qt
2)	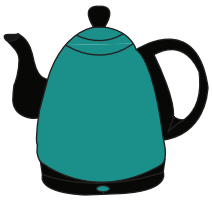 6 c	= 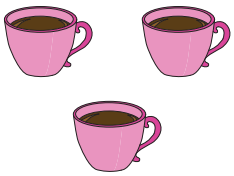	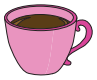 = _____ c
3)	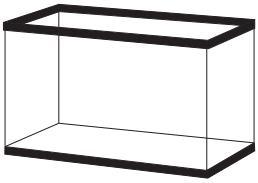 12 gal	= 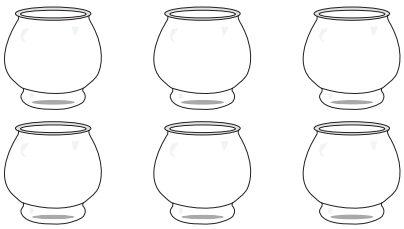	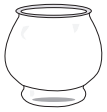 = _____ gal
4)	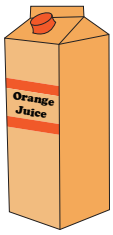 30 fl.oz	= 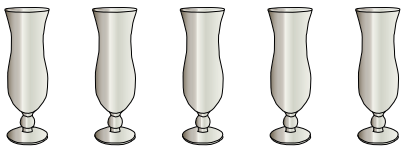	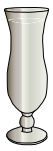 = _____ fl.oz
5)	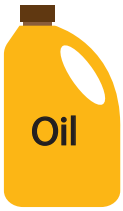 8 qt	= 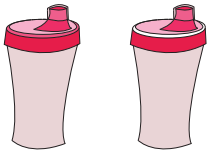	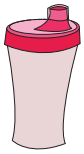 = _____ qt