Measuring Capacity | Metric Units

Write the capacity of each individual container.

1)	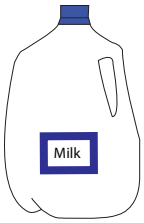 3 L	= 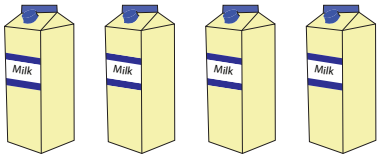	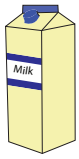 = _____ mL
2)	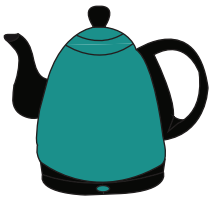 900 mL	= 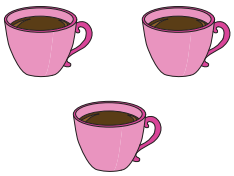	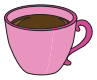 = _____ mL
3)	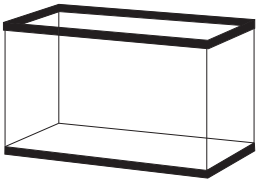 48 L	= 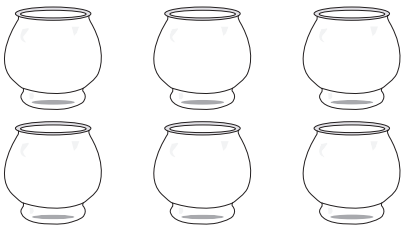	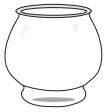 = _____ L
4)	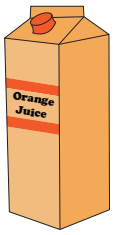 1 L	= 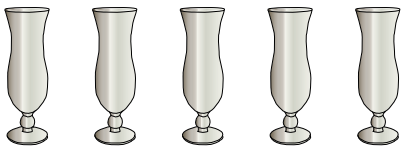	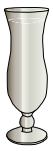 = _____ mL
5)	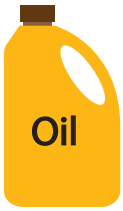 4 L	= 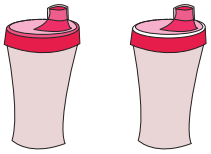	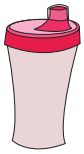 = _____ L