Radius and Diameter

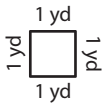

Count the squares and estimate the radius or diameter of the circle in each grid.

1)

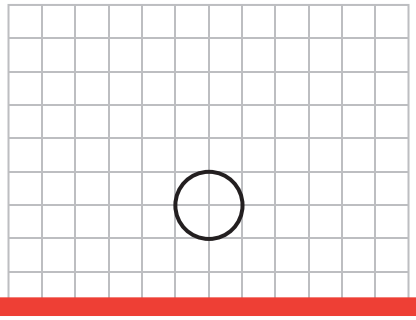

2)

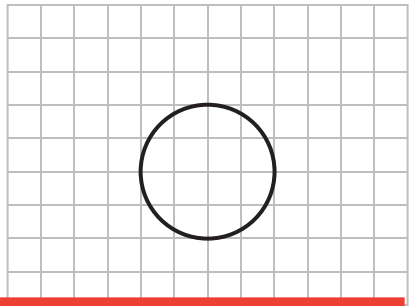

3)

Preview

Become a member to unlock unrestricted access to both printable and online worksheets.

www.tutoringhour.com

5)

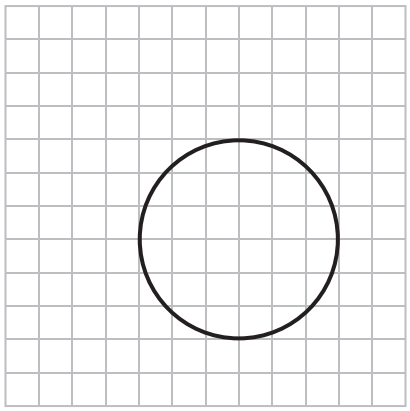

Diameter = _____

6)

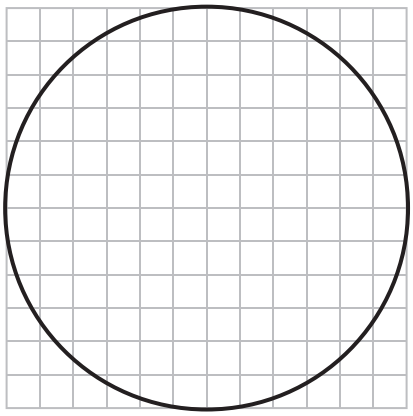

Diameter = _____