Parts of a Circle

Identify the parts of each circle.

1)

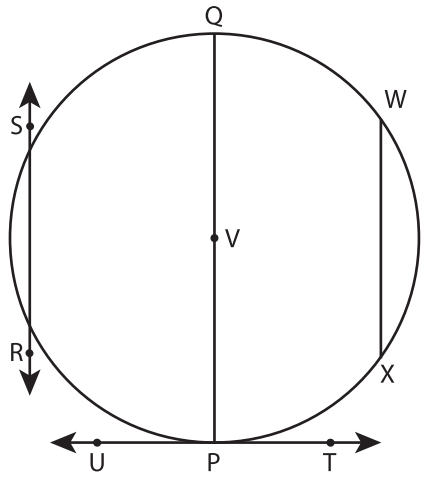

Center = _____ Chord = _____

Radius = _____ Tangent = _____

Diameter = _____ Secant = _____

2)

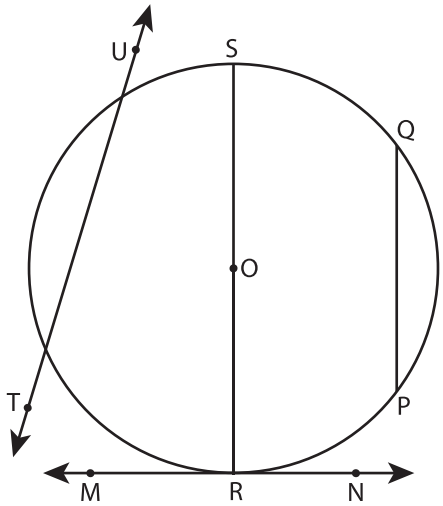

Center = _____ Chord = _____

Radius = _____ Tangent = _____

Diameter = _____ Secant = _____

3)

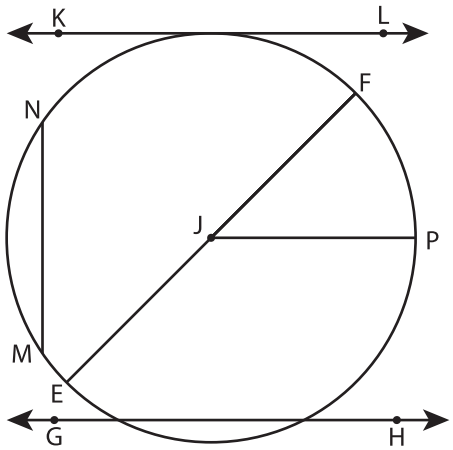

Center = _____ Chord = _____

Radius = _____ Tangent = _____

Diameter = _____ Secant = _____

4)

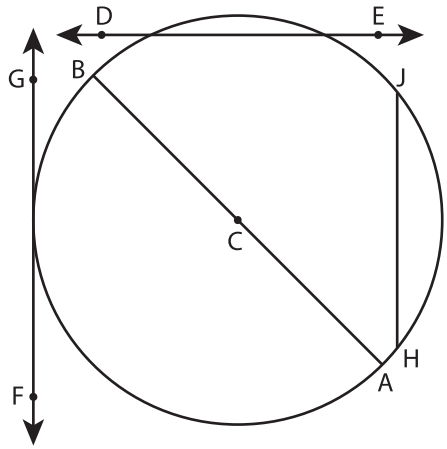

Center = _____ Chord = _____

Radius = _____ Tangent = _____

Diameter = _____ Secant = _____