Counting to 5

Count the number of pictures in each set, and circle the correct number.

1)

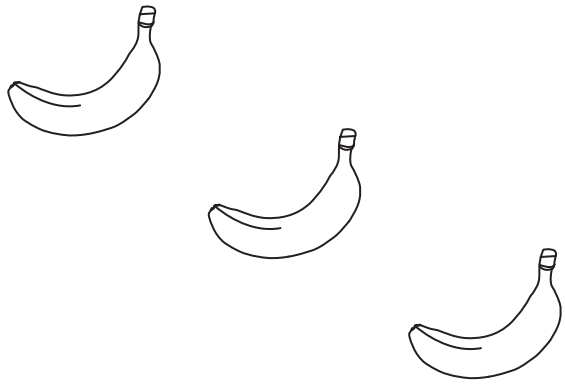

1 2 3 4 5

2)

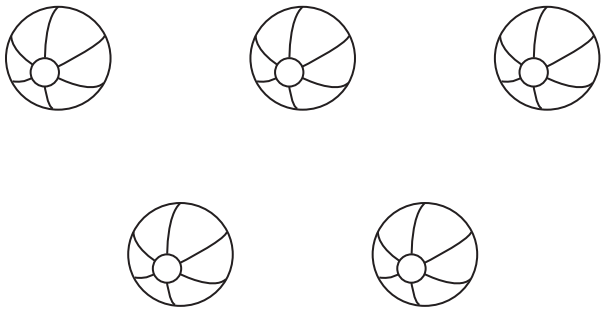

1 2 3 4 5

3)

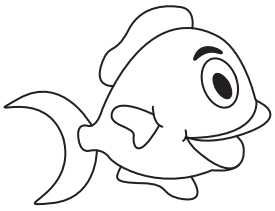

1 2 3 4 5

4)

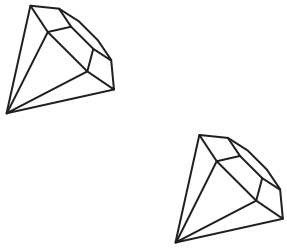

1 2 3 4 5

5)

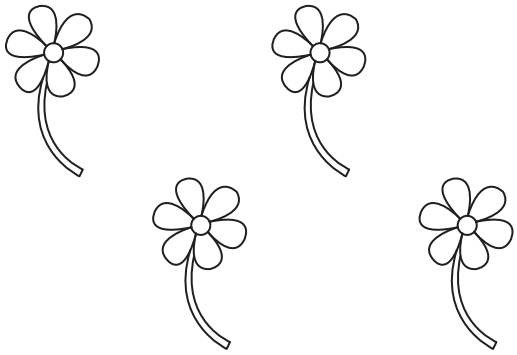

1 2 3 4 5

6)

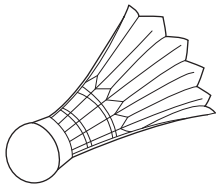

1 2 3 4 5