Addition Using Ten Frames

Find the sum.

1) 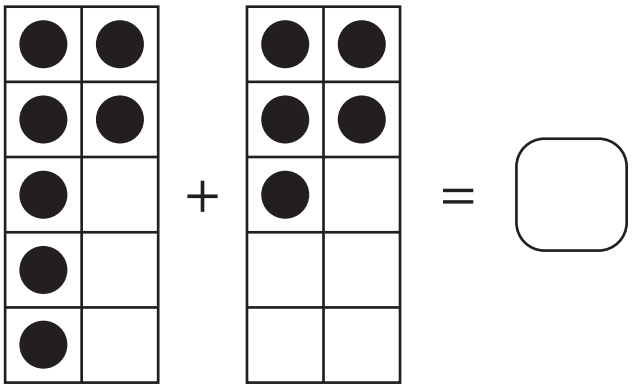

2) 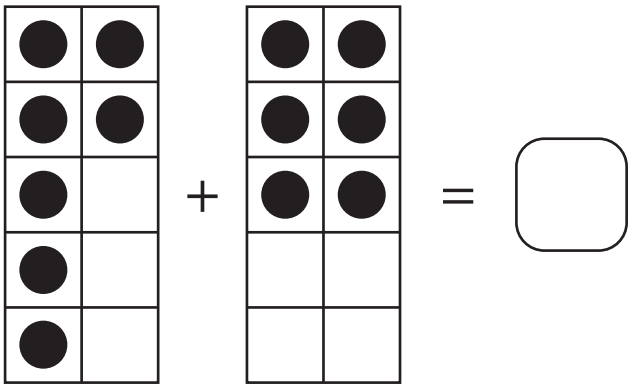

3) 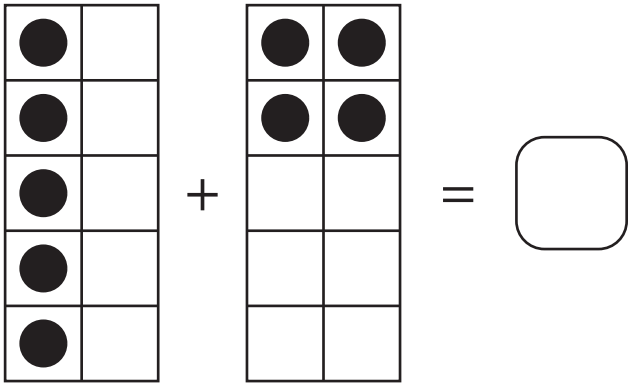

4) 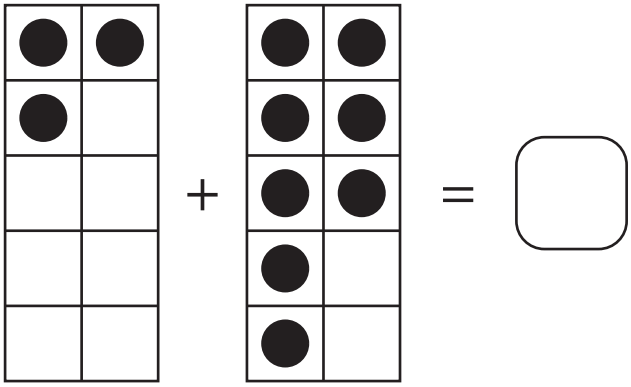

5) 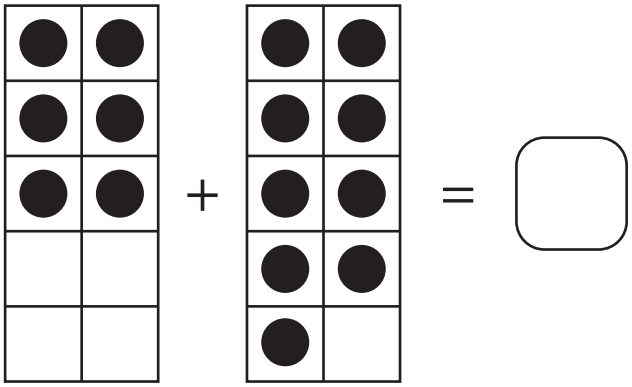

6) 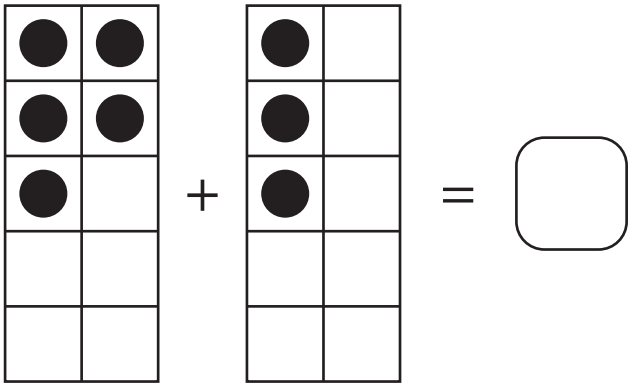

7) 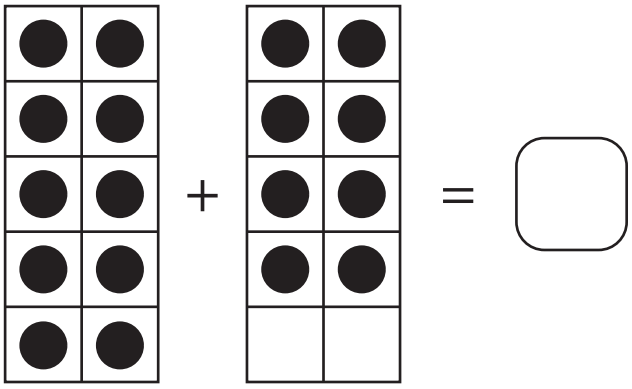

8) 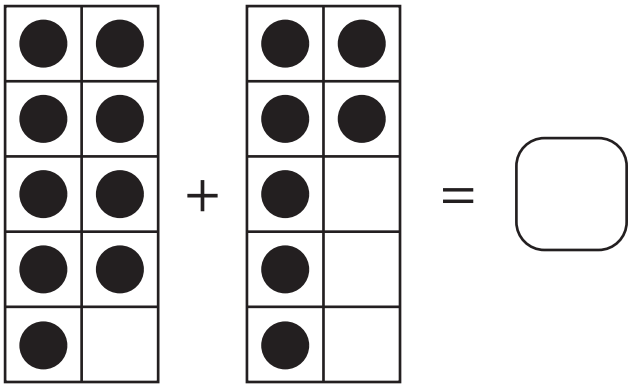