Making Ten

Write how many more counters are required to make 10 and complete the addition equation.

1)

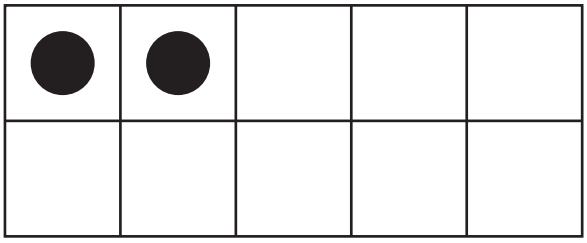

2 + ☐ = 10

2)

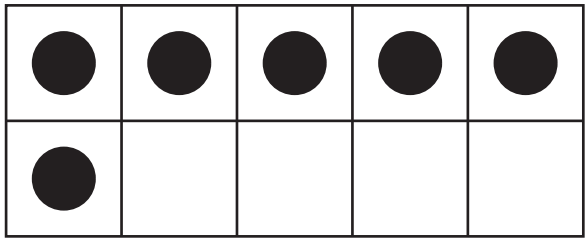

6 + ☐ = 10

3)

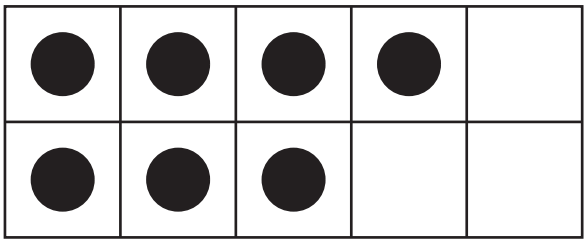

7 + ☐ = 10

4)

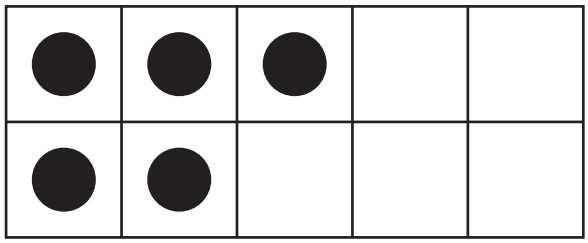

5 + ☐ = 10

5)

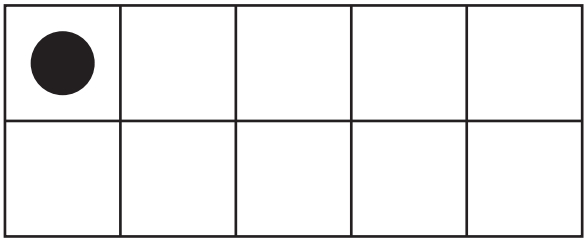

1 + ☐ = 10

6

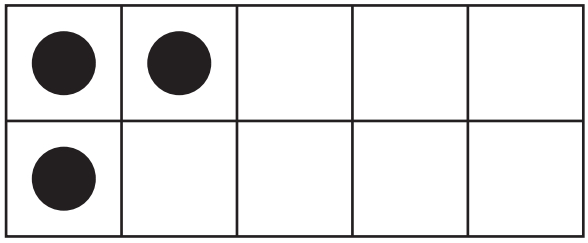

3 + ☐ = 10

7

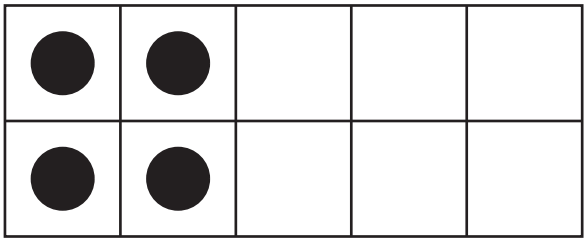

4 + ☐ = 10

8)

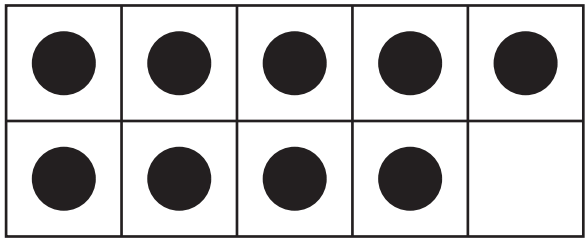

9 + ☐ = 10