Making Ten

Write how many more counters are required to make 10 and complete the addition equation.

1)

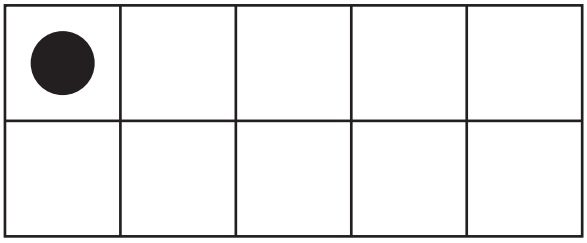

1 + ☐ = 10

2)

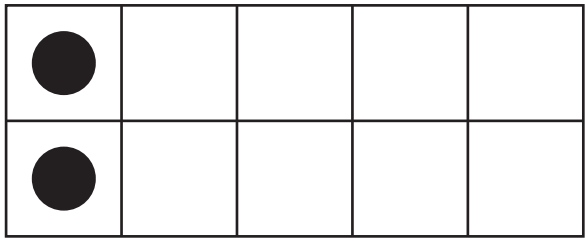

2 + ☐ = 10

3)

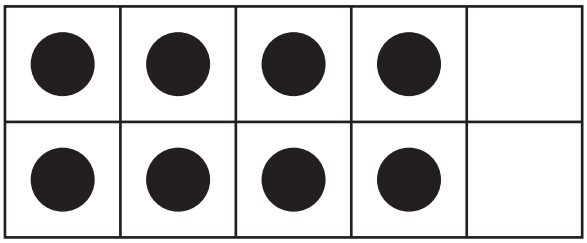

8 + ☐ = 10

4)

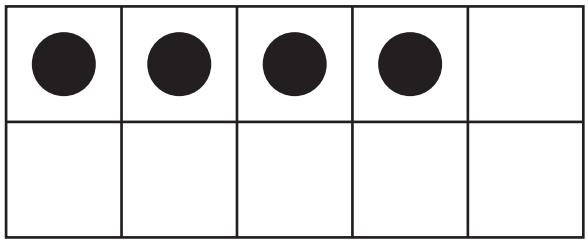

4 + ☐ = 10

5)

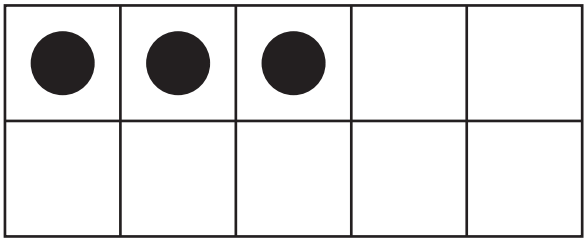

3 + ☐ = 10

6

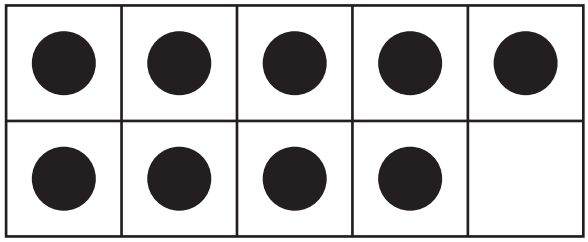

9 + ☐ = 10

7

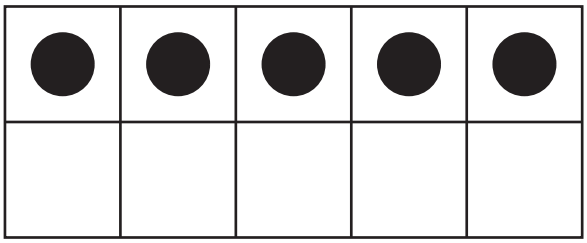

5 + ☐ = 10

8)

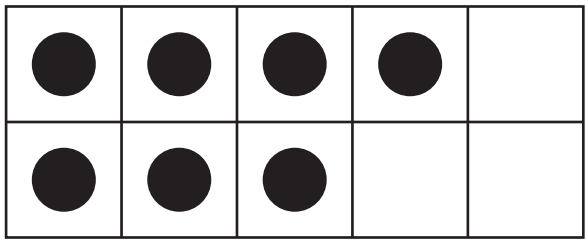

7 + ☐ = 10