Dividing Decimals Using Number Lines

Write the division sentence that describes each model.

1)

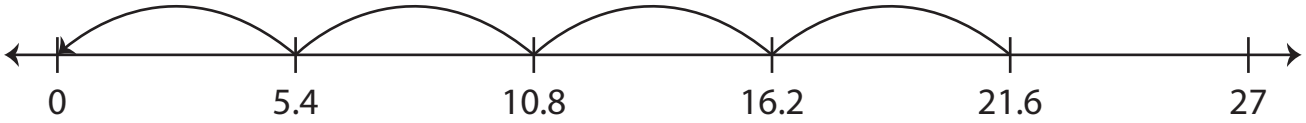

_____ ÷ _____ = _____

2)

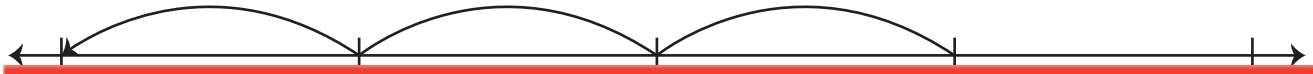

3)

4)

Preview

Become a member to unlock unrestricted access to both printable and online worksheets.

www.tutoringhour.com

5)

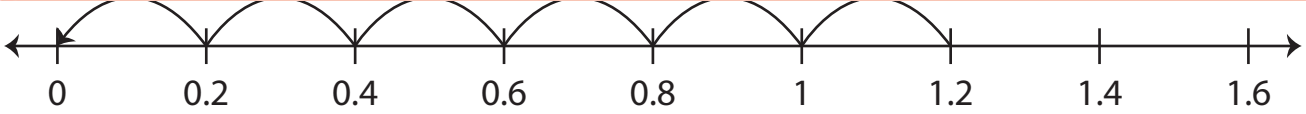

_____ ÷ _____ = _____

6)

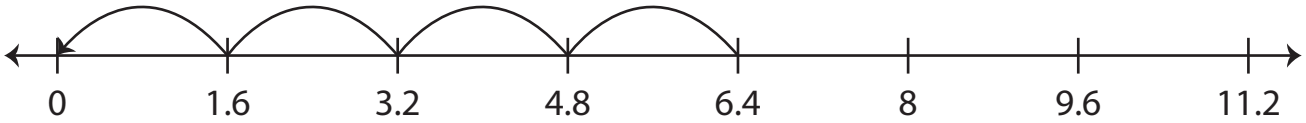

_____ ÷ _____ = _____