Subtracting Decimals Using Blocks | Hundredths

Tens	ones	Tenths	Hundredths
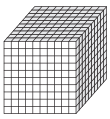	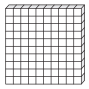	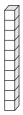	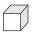

1) 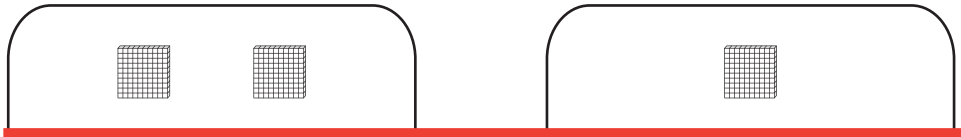

2)

3) 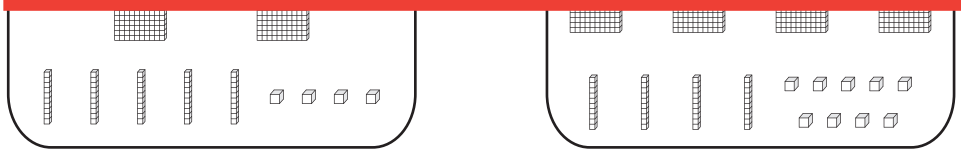

4) 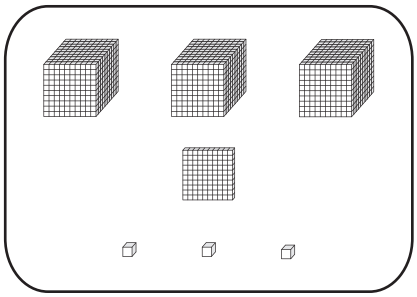 – 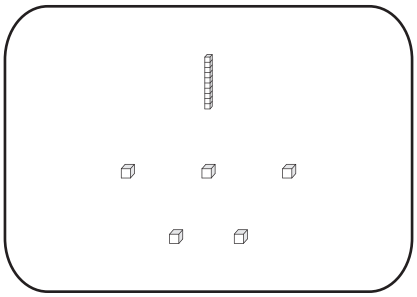 = _____

Preview

Become a member to unlock unrestricted access to both printable and online worksheets.

www.tutoringhour.com