Subtracting Decimals Using Blocks | Hundredths

Tens	ones	Tenths	Hundredths
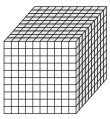	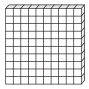	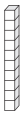	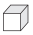

1) 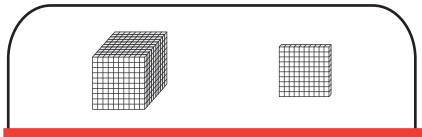 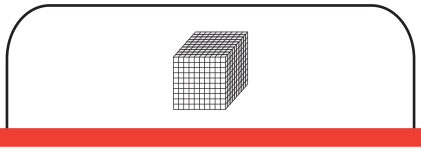 _____

2) _____

3) 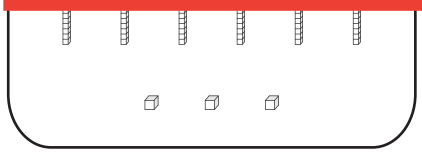 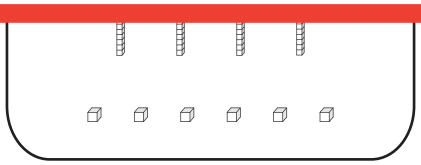 _____

4) 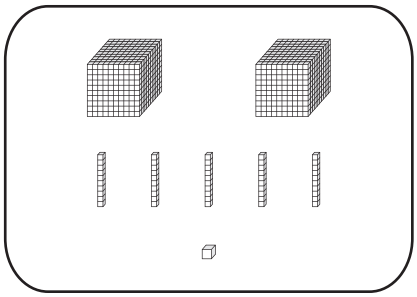 – 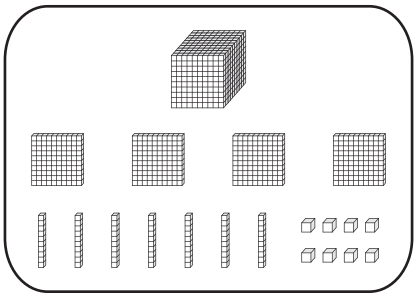 = _____

Preview

Become a member to unlock unrestricted access to both printable and online worksheets.

www.tutoringhour.com