Subtracting Decimals Using Blocks | Thousandths

Ones	Tenths	Hundredths	Thousandths
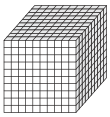	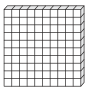	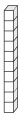	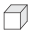

1) 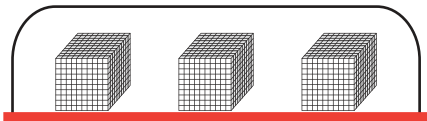 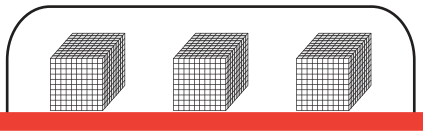 _____

2) _____

Preview

Become a member to unlock unrestricted access to both printable and online worksheets.

www.tutoringhour.com

3) 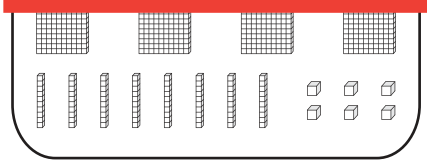 – 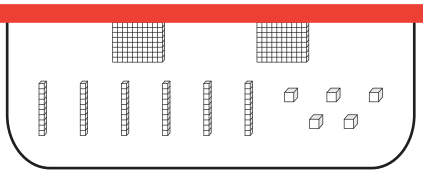 = _____

4) 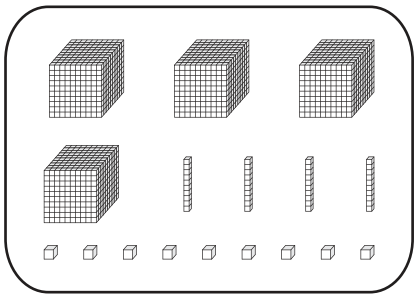 – 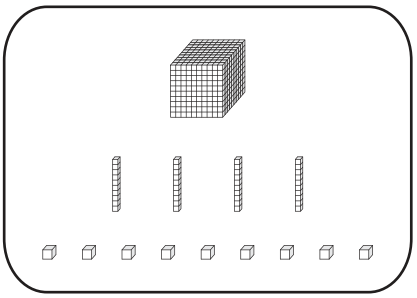 = _____