Subtracting Decimals Using Blocks | Hundredths

Tens	Ones	Tenths	Hundredths
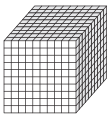	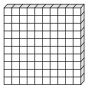	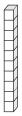	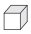

1) 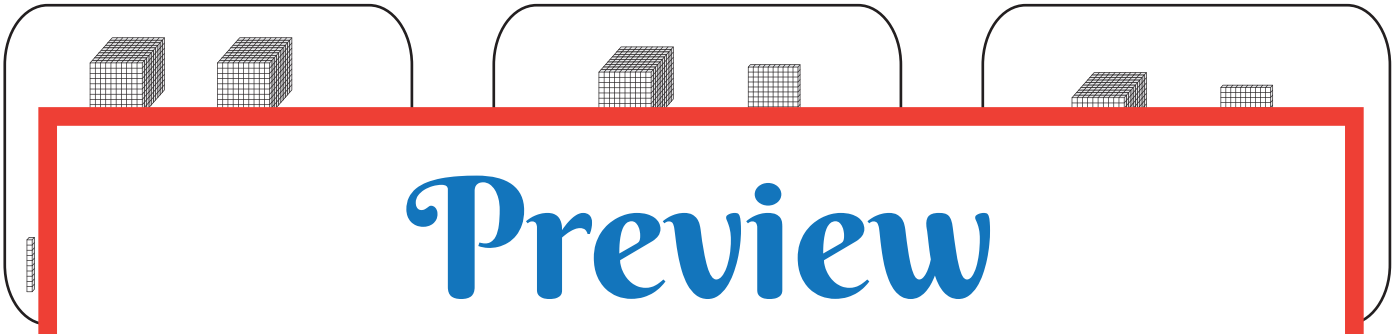

Preview

Become a member to unlock unrestricted access to both printable and online worksheets.

www.tutoringhour.com

2) 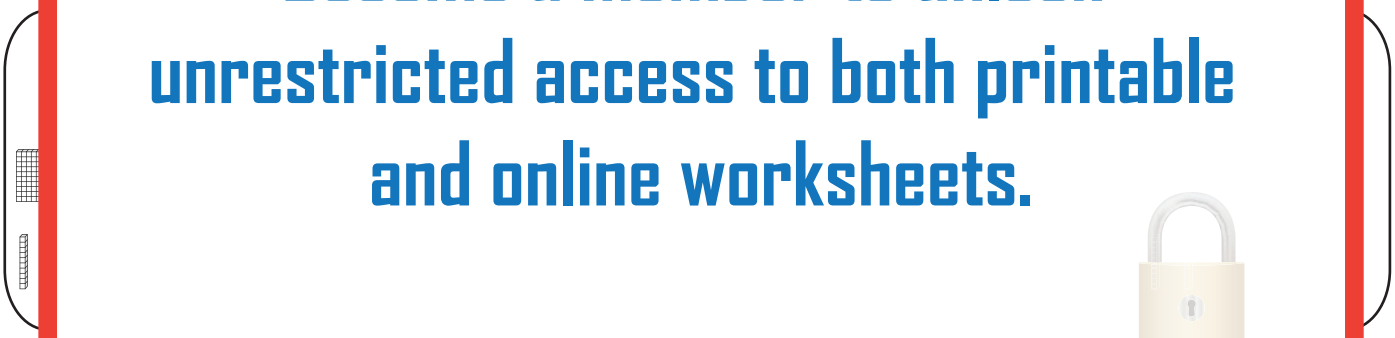

_____ – _____ – _____

3) 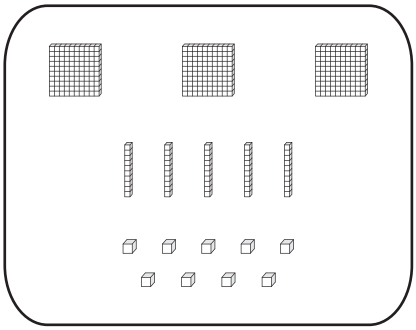 – 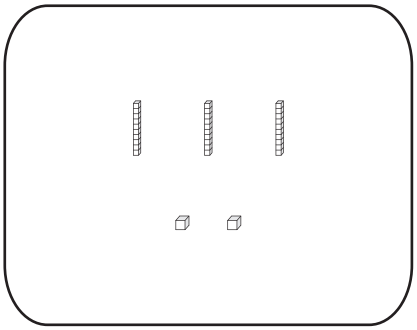 = 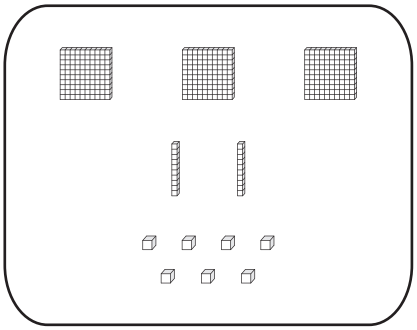

_____ – _____ = _____