Length of a Line Segment

Find the length of each line segment. Round your answer to two decimal places.

1)

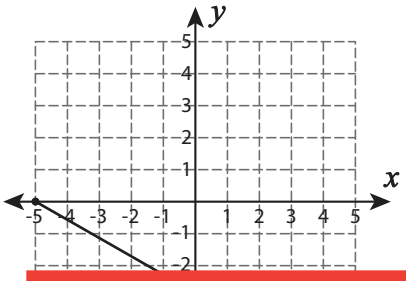

2)

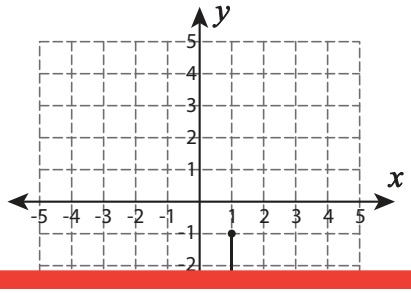

3)

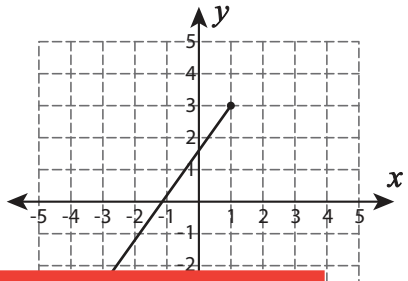

4)

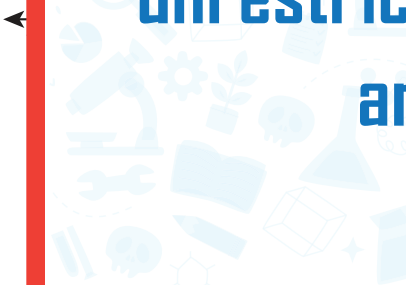

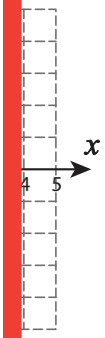

Preview

Become a member to unlock unrestricted access to both printable and online worksheets.

www.tutoringhour.com

7)

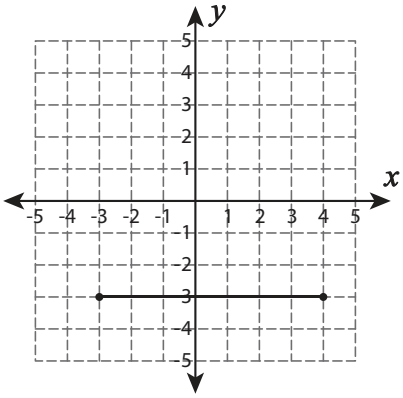

8)

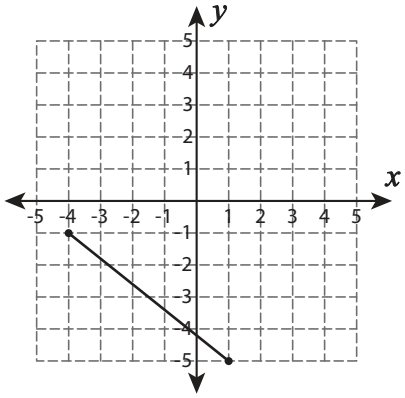

9)

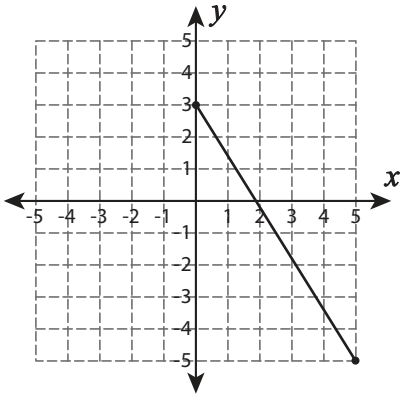