Division with Arrays

Complete the division sentence that describes each array.

1)

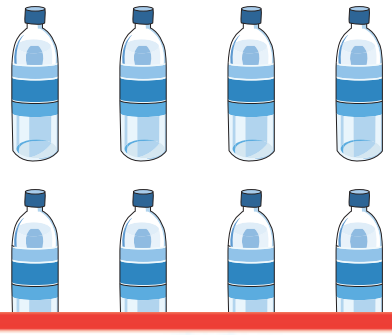

2)

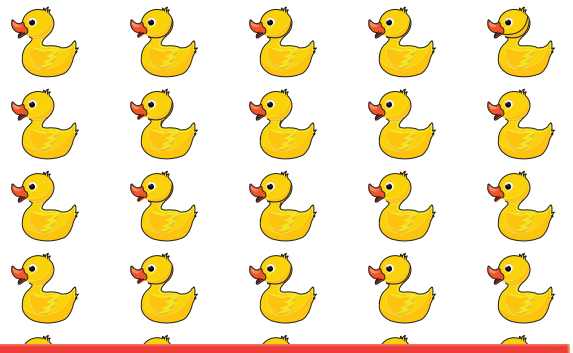

3)

Preview

Become a member to unlock unrestricted access to both printable and online worksheets.

www.tutoringhour.com

5)

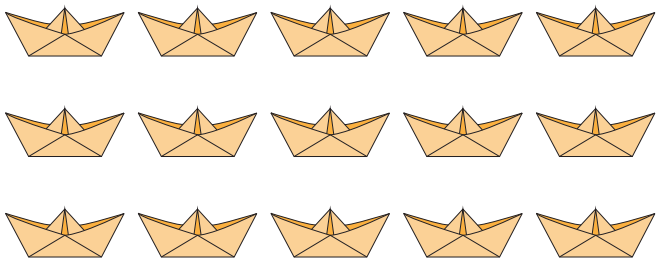

☐ ÷ 5 = 3

6)

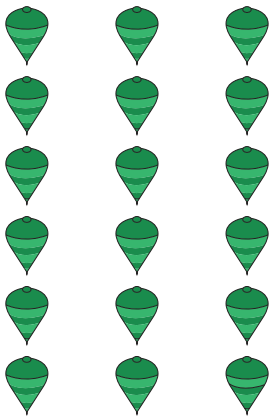

18 ÷ 6 = ☐