Equal Groups

Write a division equation to describe each model.

1)

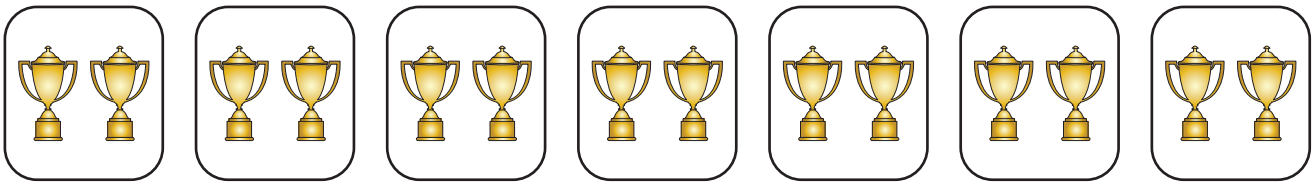

_____ ÷ _____ = _____ groups

2)

3)

4)

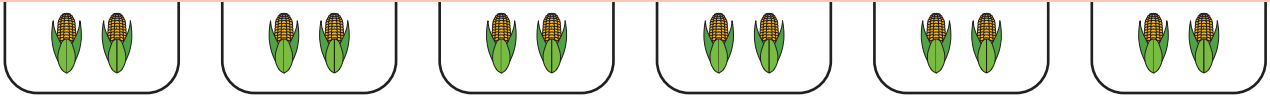

_____ ÷ _____ = _____ groups

5)

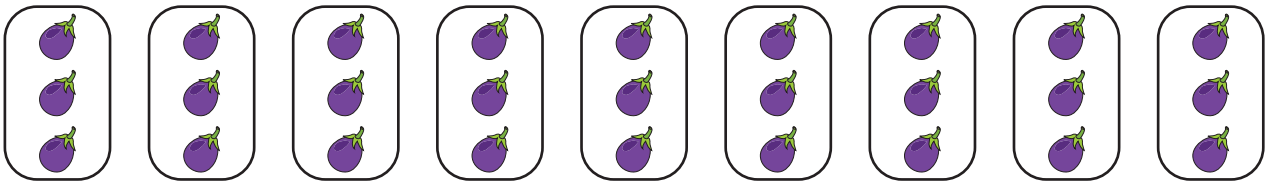

_____ ÷ _____ = _____ groups

Preview

Become a member to unlock unrestricted access to both printable and online worksheets.

www.tutoringhour.com