Open and Closed Circuits

Observe each diagram and label the circuit as open or closed.

1)

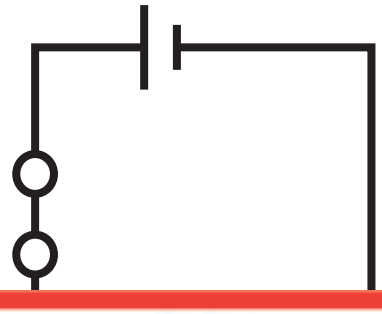

2)

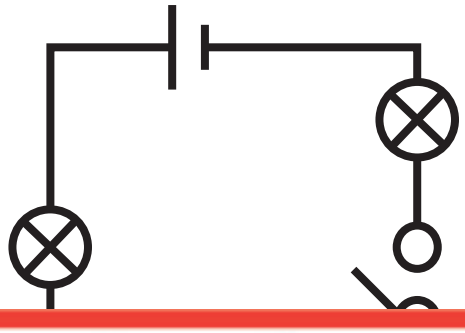

3)

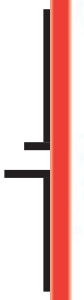

Preview

Become a member to unlock unrestricted access to both printable and online worksheets.

www.tutoringhour.com

5)

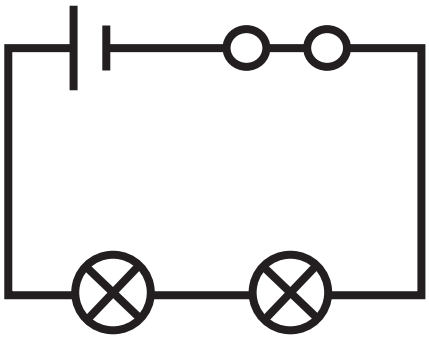

_____

6)

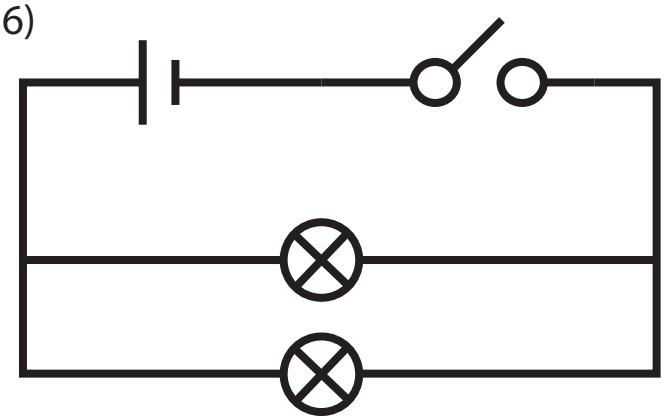

_____