Static Electricity

Observe the pictures and answer the questions on transfer of charges.

A)

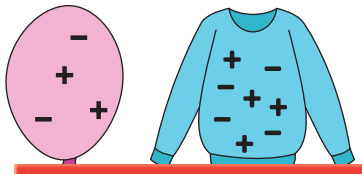

The balloon has not been rubbed with the sweater.

1) Before the balloon and sweater are rubbed together:

a) What kind of charge does the balloon have?

☐ positive ☐ negative ☐ neutral

b) What kind of charge does the sweater have?

Preview

Become a member to unlock unrestricted access to both printable and online worksheets.

www.tutoringhour.com

B)

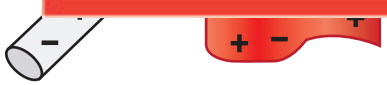

Picture 1

b) What kind of charge does the silk cloth have?

☐ positive ☐ negative ☐ neutral

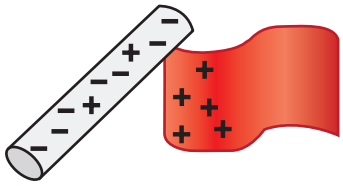

The steel rod has been rubbed with the silk cloth.

Picture 2

2) After the steel rod is rubbed with the silk cloth:

a) The steel rod becomes _____ charged, and the silk cloth becomes _____ charged.

b) _____ charges move from the silk cloth to the steel rod.