Prime Factor Trees

Complete the prime factor tree for each numeral.

1)

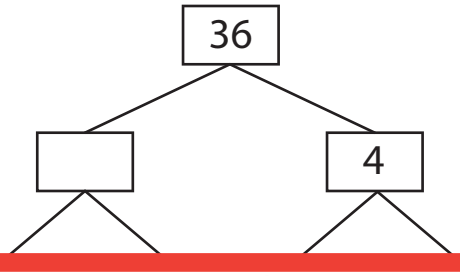

2)

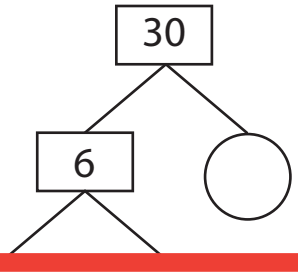

Preview

Become a member to unlock unrestricted access to both printable and online worksheets.

www.tutoringhour.com

3)

5)

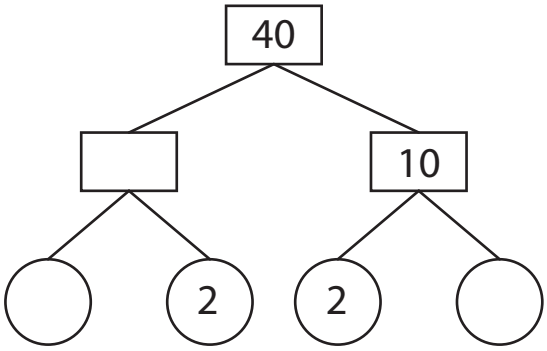

6)

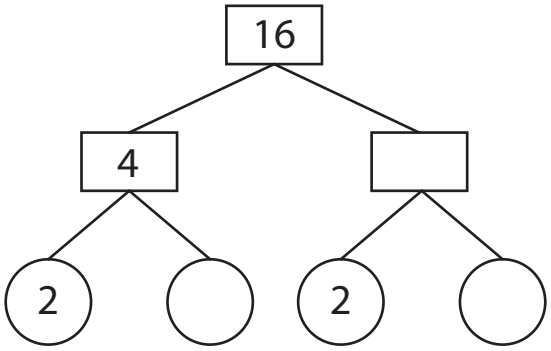