Adding Fractions on a Number Line

Draw hops on each number line and complete the addition sentence.

1)

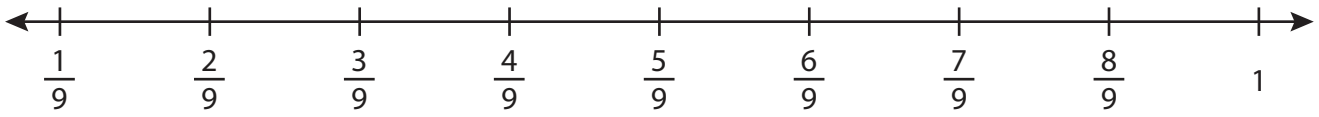

$\frac{4}{9} + \frac{3}{9} =$ _____

2)

3)

4)

Preview

Become a member to unlock unrestricted access to both printable and online worksheets.

www.tutoringhour.com

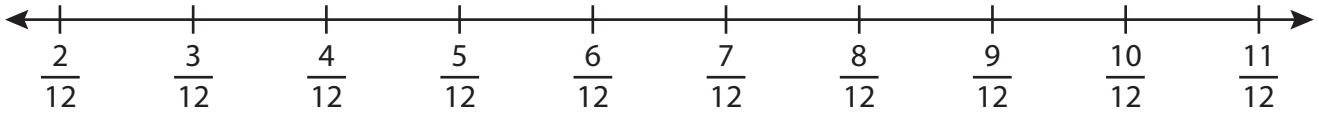

5)

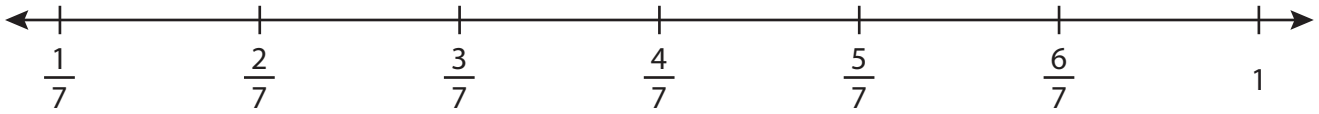

$\frac{3}{7} + \frac{2}{7} =$ _____