Comparing Fractions

Observe the fraction models, and compare the fractions using >, <, or =.

1)

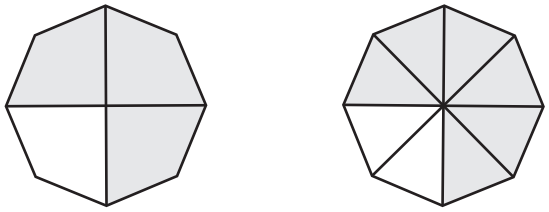

2)

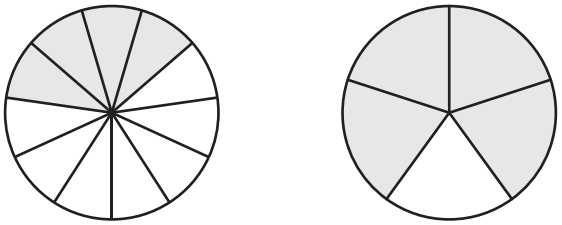

3)

Preview

Become a member to unlock unrestricted access to both printable and online worksheets.

www.tutoringhour.com

5)

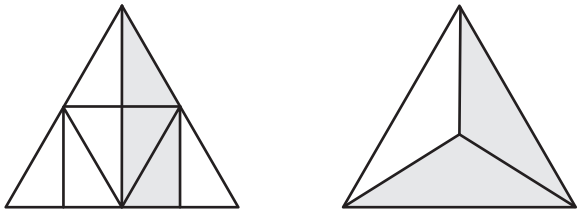

$\frac{3}{8}$ ◯ $\frac{2}{3}$

6)

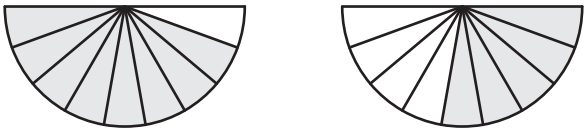

$\frac{8}{9}$ ◯ $\frac{5}{9}$