Comparing Fractions

Observe the fraction models, and compare the fractions using >, <, or =.

1)

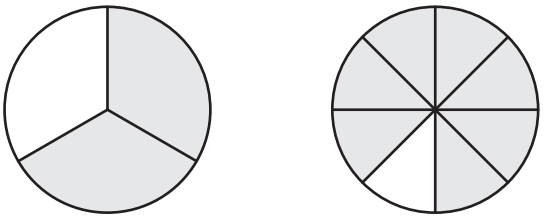

2)

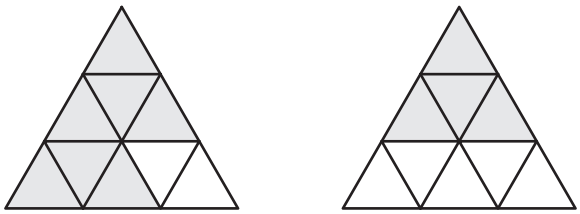

3)

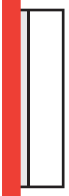

Preview

Become a member to unlock unrestricted access to both printable and online worksheets.

www.tutoringhour.com

5)

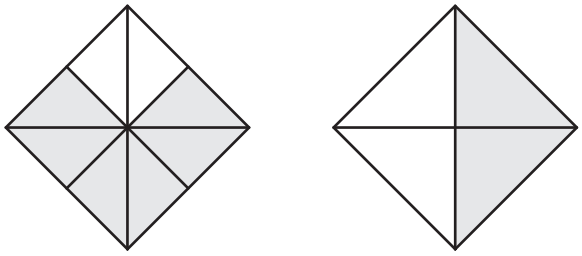

$\frac{6}{8}$ ◯ $\frac{2}{4}$

6)

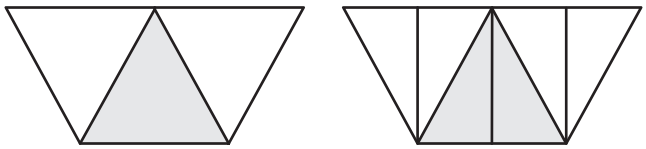

$\frac{1}{3}$ ◯ $\frac{2}{6}$