Dividing Fractions | Visual Models

Divide the whole numbers by unit fractions using the models given.

1)

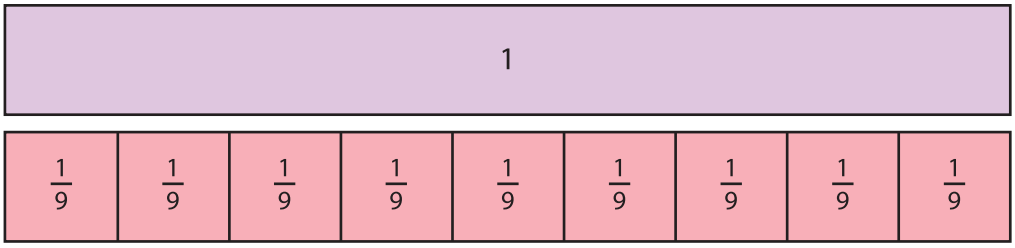

$1 \div \frac{1}{9} =$ _____

2)

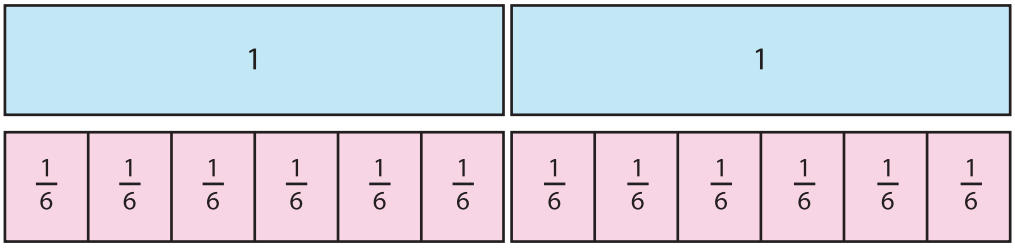

$2 \div \frac{1}{6} =$ _____

3)

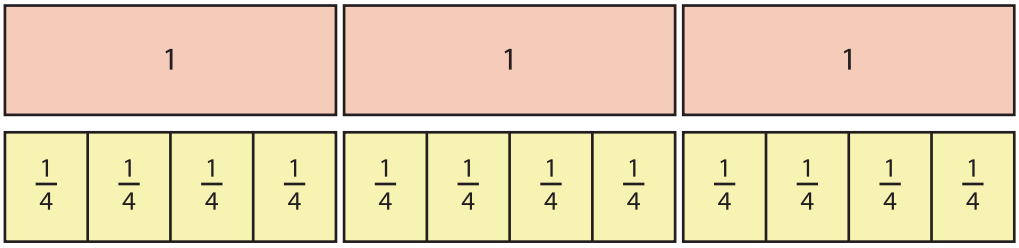

$3 \div \frac{1}{4} =$ _____

4)

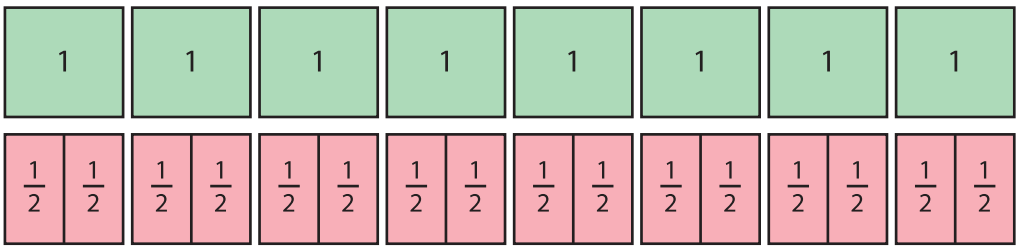

$8 \div \frac{1}{2} =$ _____

5)

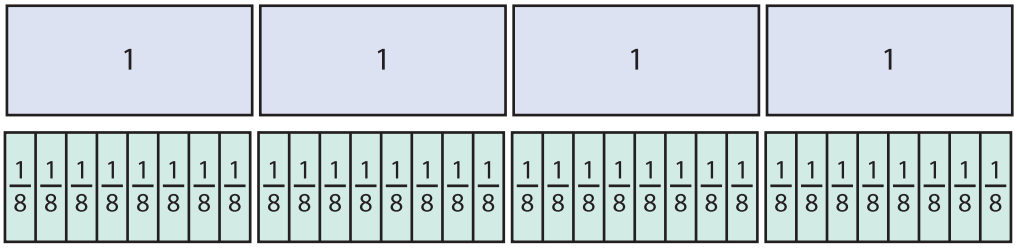

$4 \div \frac{1}{8} =$ _____