Fractions of a Group

Observe each group of pictures and write the fraction to show what part of the set is colored.

1)

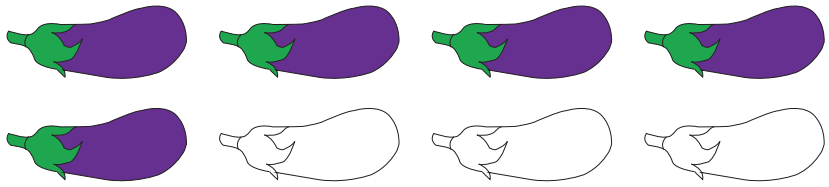

2)

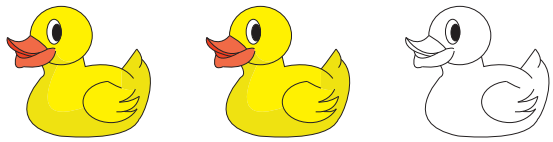

3)

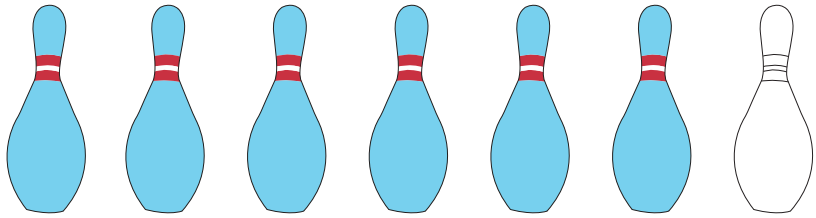

4)

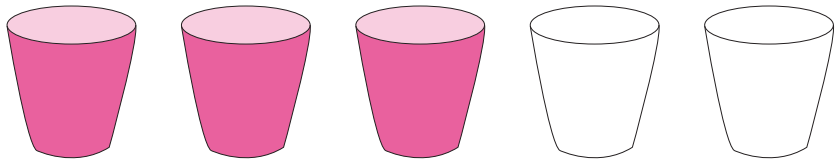

5)

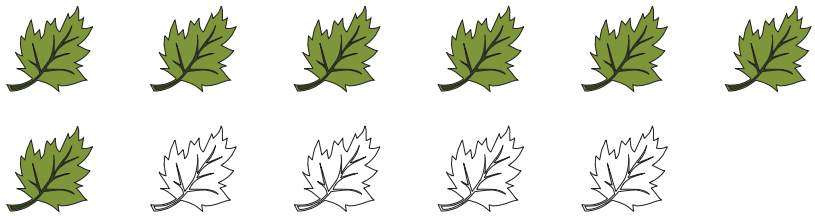