Multiplying Fractions | Area Model

Find the product using the area model.

1)

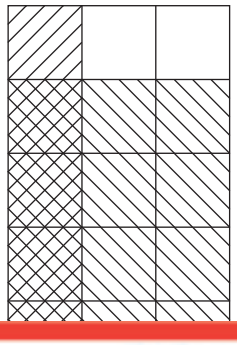

2)

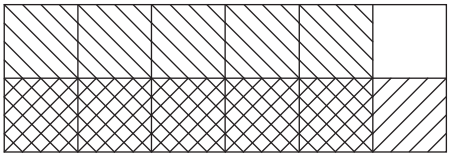

3)

Preview

Become a member to unlock unrestricted access to both printable and online worksheets.

www.tutoringhour.com

5)

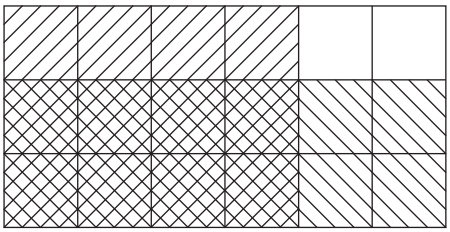

6)

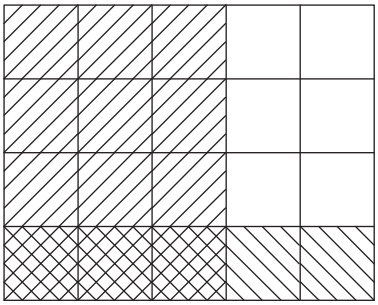

$\frac{4}{6} \times \frac{2}{3} =$ _____

$\frac{3}{5} \times \frac{1}{4} =$ _____