Multiplying Fractions | Area Model

Find the product using the area model.

1)

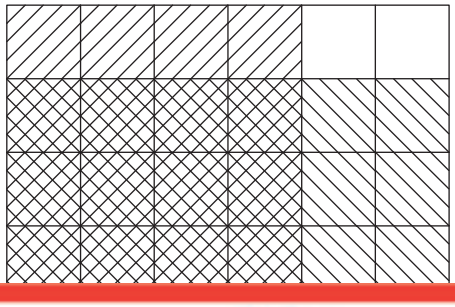

2)

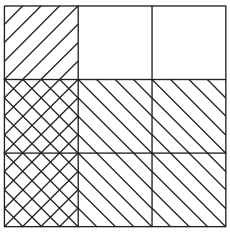

3)

Preview

Become a member to unlock unrestricted access to both printable and online worksheets.

www.tutoringhour.com

5)

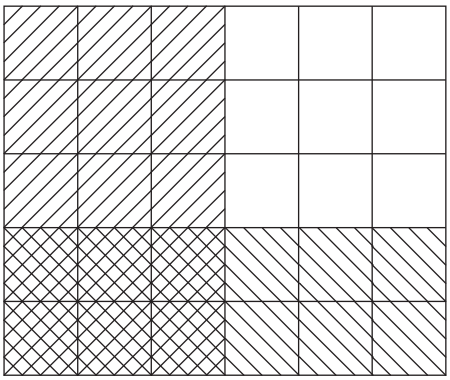

$\frac{3}{6} \times \frac{2}{5} =$ _____

6)

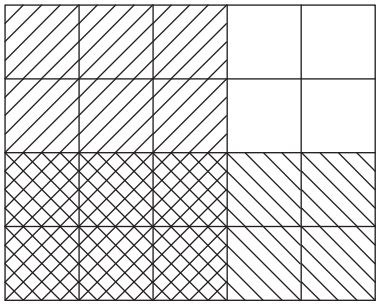

$\frac{3}{5} \times \frac{2}{4} =$ _____