Multiplying Fractions | Models

A) 1)

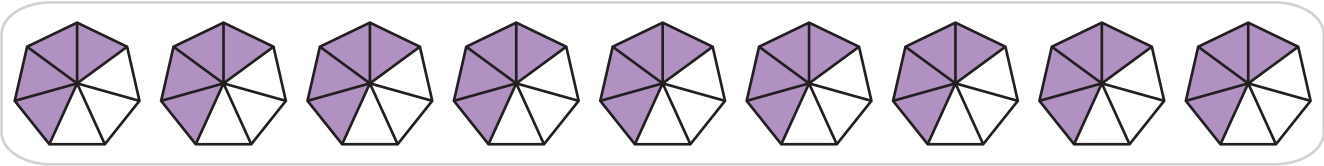

a) How many $\frac{1}{7}$ parts in the model above are shaded?

$9 \times \frac{4}{7} =$ _____ $\times \frac{1}{7}$

2

Preview

Become a member to unlock unrestricted access to both printable and online worksheets.

www.tutoringhour.com

B) 1

a)

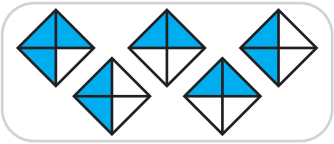

b)

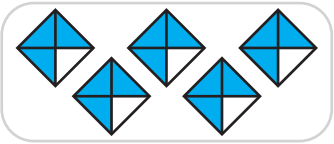

2) Which model represents the product $2 \times \frac{5}{9}$?

a)

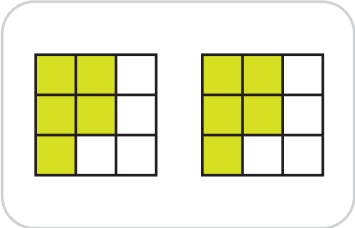

b)

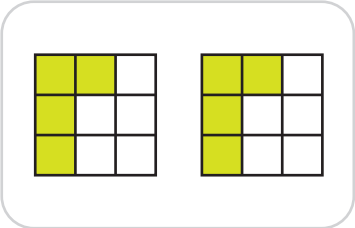