Identifying Fourths

A) Write what part of each shape is shaded.

1)

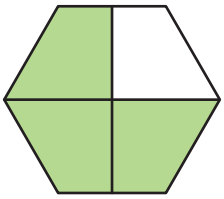

_____

2)

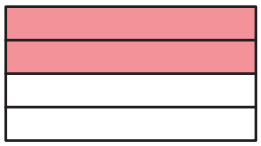

_____

B) 1) Which of the following models represents one-fourth?

a) 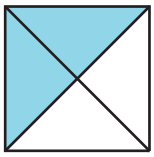

b) 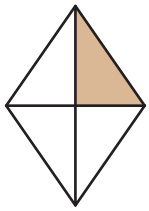

c) 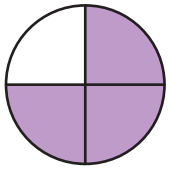

2) Which of the following models does not represent three-fourths?

a) 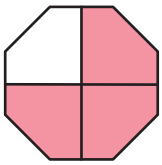

b) 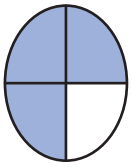

c) 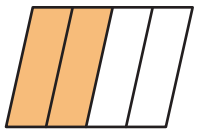

C)

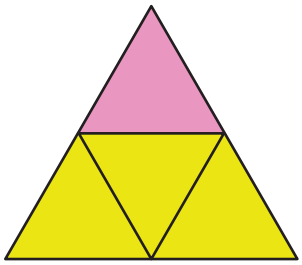

1) What part of the triangle is pink?

2) What part of the triangle is yellow?

3) How many fourths make a whole?