One-Step Inequalities

Choose the graph that represents the solution of each inequality.

1) $-18 + x \geq 6$

a) 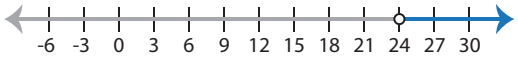

b) 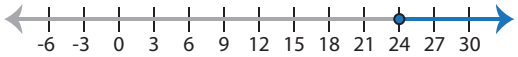

c) 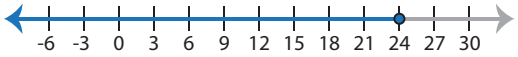

d) 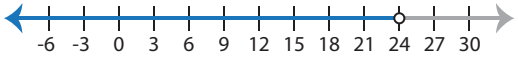

2) $\frac{x}{8}$

a)

c)

3) $4x$

a)

c)

4) $\frac{x}{2}$

Preview

Become a member to unlock unrestricted access to both printable and online worksheets.

www.tutoringhour.com

a) 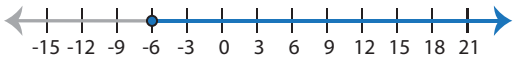

b) 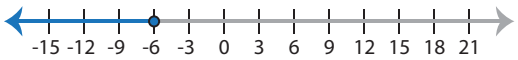

c) 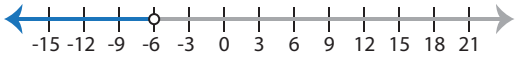

d) 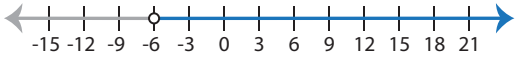

5) $x - 5 > 3$

a) 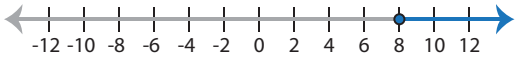

b) 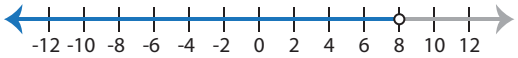

c) 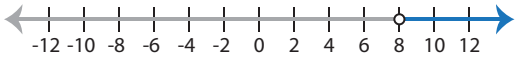

d) 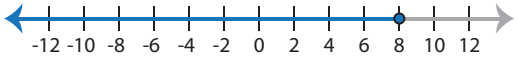