Opposite Value of Integers

A) Write the opposite value of each integer.

1) Opposite of 79 _____

2) Opposite of 47 _____

3) Opposite of –54 _____

4) Opposite of 3 _____

5) Opposite of –10 _____

6) Opposite of –32 _____

7) Opposite of –21 _____

8) Opposite of –65 _____

B) Mark each integer and its opposite value on the number line.

1) –4

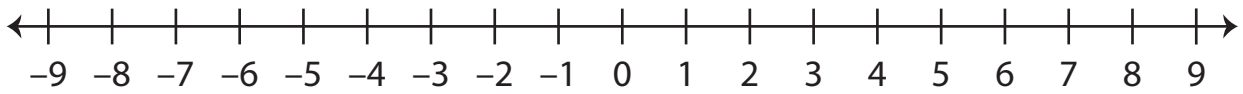

2) 6

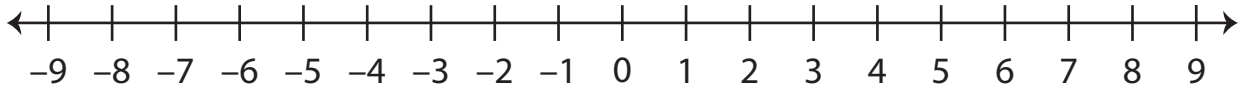

3) –1

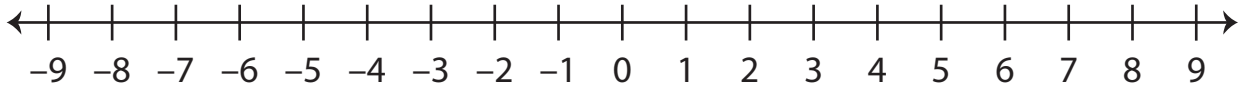

4) –5

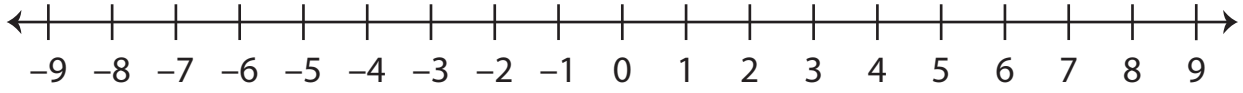