Ordering Integers on a Number Line

A) Plot the integers on the number line, and write them in increasing order.

1)

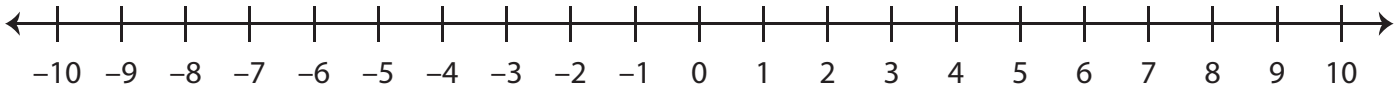

4, 10, −3, −5

2)

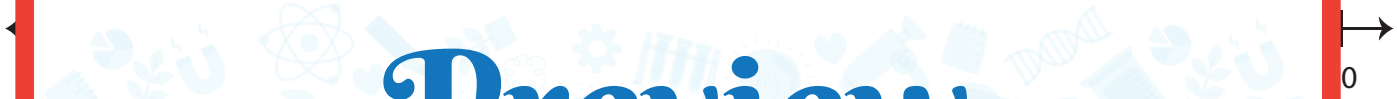

−1, 2, 6, −8

3)

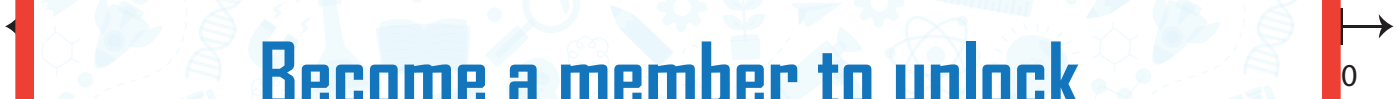

B)

1)

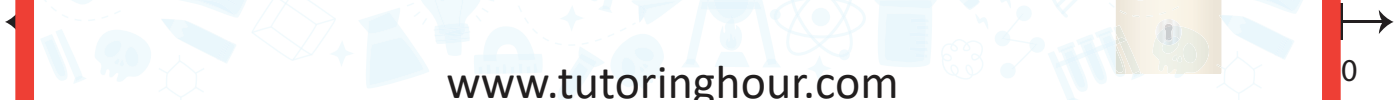

2)

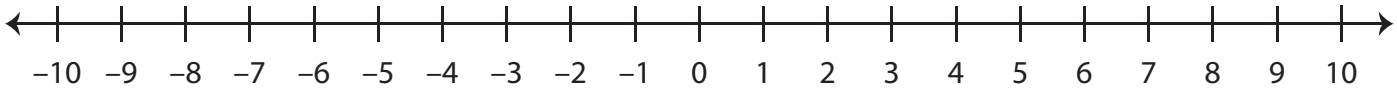

7, −4, 5, −9

3)

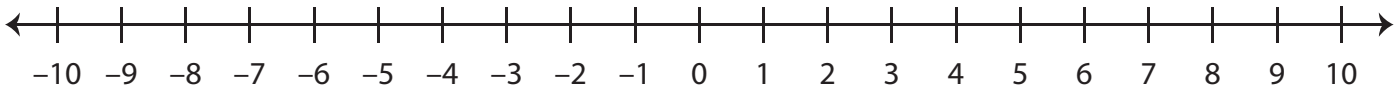

0, 3, −8, −6

Preview

Become a member to unlock unrestricted access to both printable and online worksheets.

www.tutoringhour.com