Reading a Ruler | cm and mm

Write the reading indicated by the pointer on each ruler.

1)

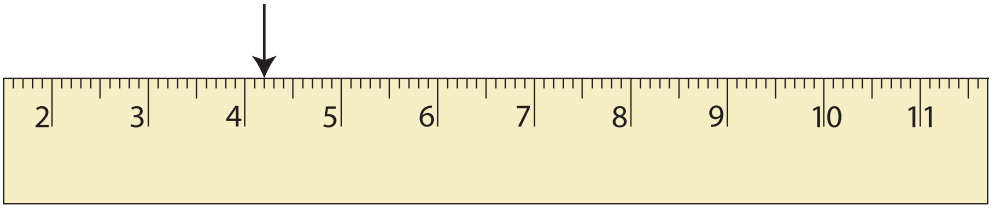

_____ cm _____ mm

2)

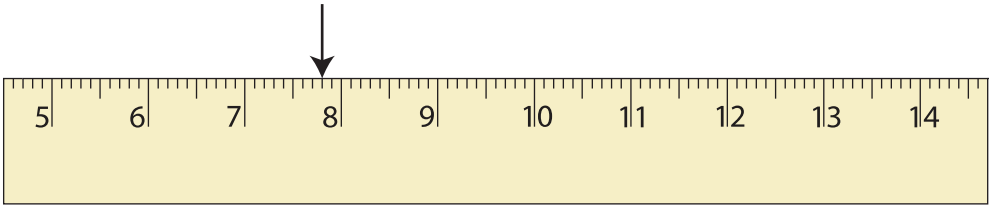

_____ cm _____ mm

3)

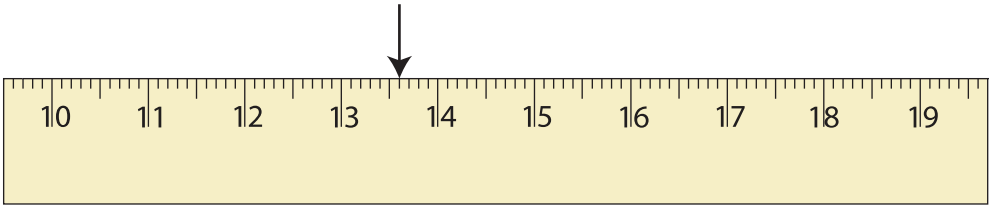

_____ cm _____ mm

4)

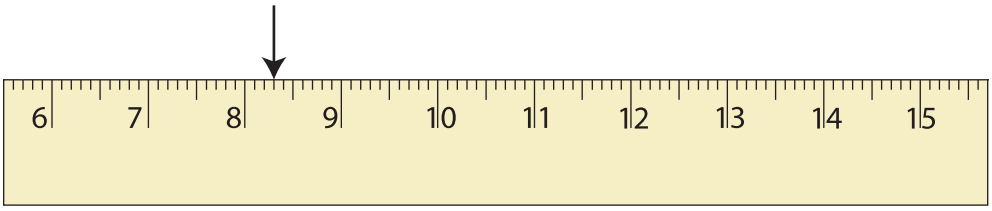

_____ cm _____ mm

5)

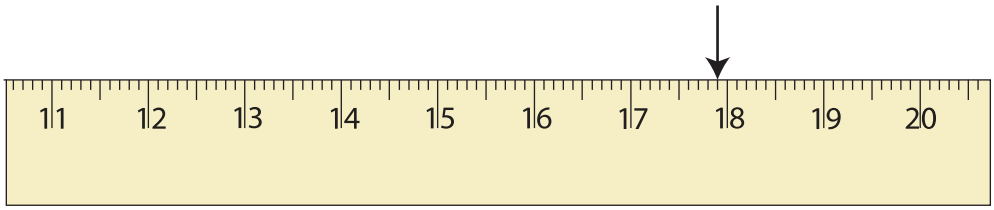

_____ cm _____ mm

6)

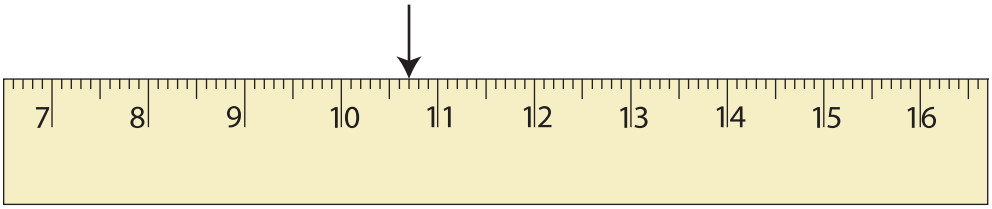

_____ cm _____ mm