Lines, Rays, and Line Segments

Choose the correct option.

1) Which of these figures is a line segment?

a) 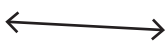
b) 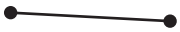
c) 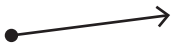
d) 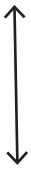

2) Which of the following is a line?

a) 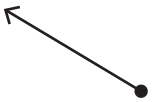
b) 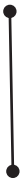
c) 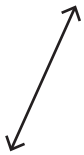
d) 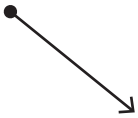

3) Which of these figures is a ray?

a) 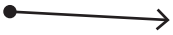
b) 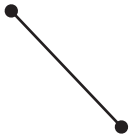
c) 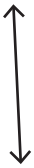
d) 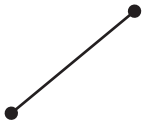

4) Which of the following is a line segment?

a) 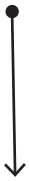
b) 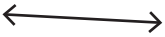
c) 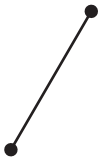
d) 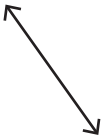

5) Which of the following is a ray?

a) 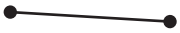
b) 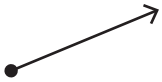
c) 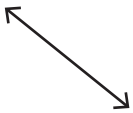
d) 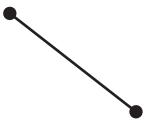

6) Which of these figures is a line?

a) 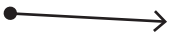
b) 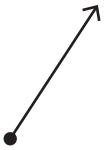
c) 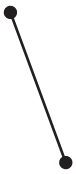
d) 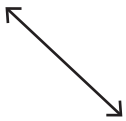