Graphing Linear Equations

1) Which of the following graphs represents the equation $y = -3x$?

a) 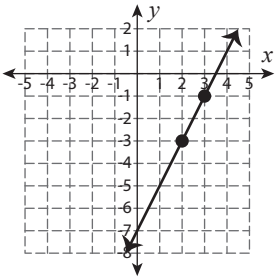

b) 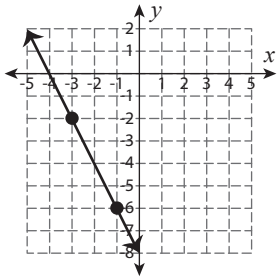

c) 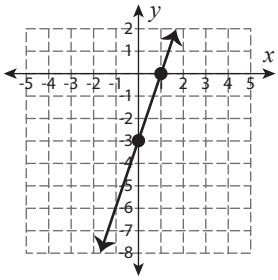

d) 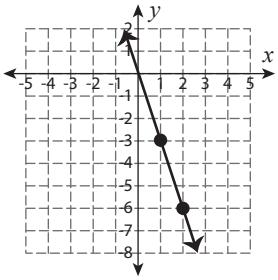

2) Which of the following graphs represents the equation $y = \frac{2}{5}x$?

a) 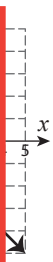

3) Wh

a) 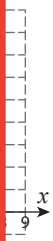

4) Wh

a) 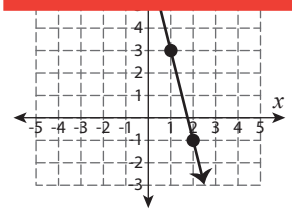

b) 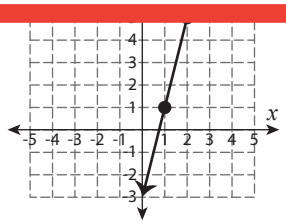

c) 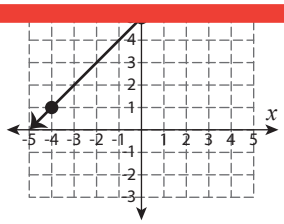

d) 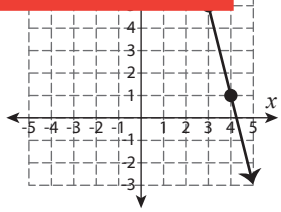

5) Which of the following graphs represents the equation $y = -x - 1$?

a) 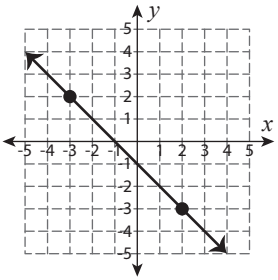

b) 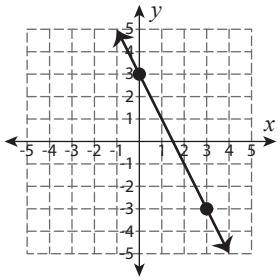

c) 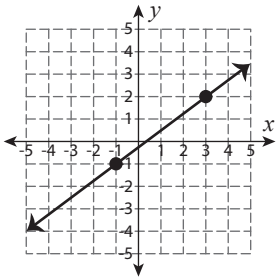

d) 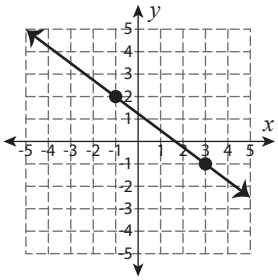

Preview

Become a member to unlock unrestricted access to both printable and online worksheets.

www.tutoringhour.com