Graphing Linear Equations

Complete each table by assuming values for x. Plot the points and graph the line.

1) $x - 2y = 6$

2) $4x - 5y = 40$

3) $2x + y = -1$

4) 10

Preview

Become a member to unlock unrestricted access to both printable and online worksheets.

www.tutoringhour.com

7) $9x - 4y = 36$

8) $x + 2y = 4$

9) $x - 8y = 48$
