Properties of Magnets

Look at the pictures that illustrate the properties of a magnet and complete the sentences.

1

Magnets attract objects made of _____ , _____ , and _____ .

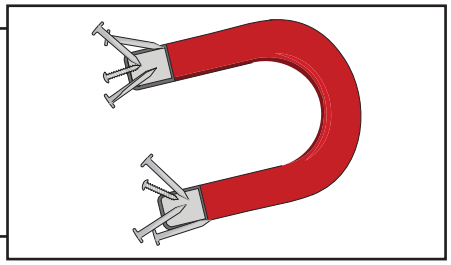

2

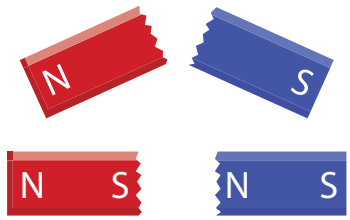

Poles always exist in _____ . They cannot be separated.

3

Magnets have two poles: the _____ and the _____ .

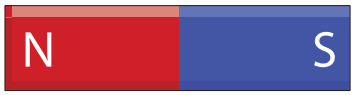

4

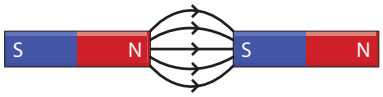

Opposite poles of two magnets _____ each other.

5

Like poles of two magnets _____ each other.

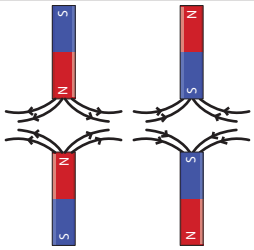

6

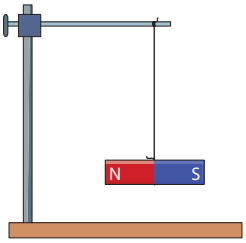

A freely suspended magnet aligns itself in the _____ direction.