Fewest Coins

Write the minimum number of coins that make each given value.

1) 48¢ ➡ ☐ + ☐ + ☐ + ☐

2)

3)

4) 30¢ ➡ ☐ + ☐ + ☐ + ☐

5) 65¢ ➡ ☐ + ☐ + ☐ + ☐

Preview

Become a member to unlock unrestricted access to both printable and online worksheets.

www.tutoringhour.com