Counting Pennies

Count the pennies in each set and write the total value in cents.

1)	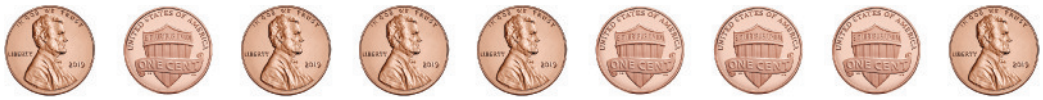	_____¢
2)	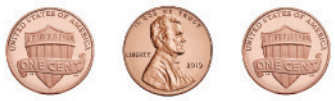	_____¢
3)	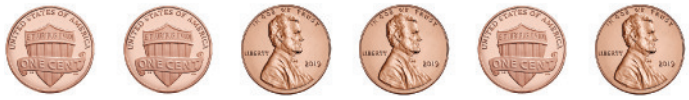	_____¢
4)	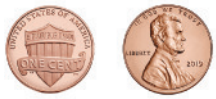	_____¢
5)	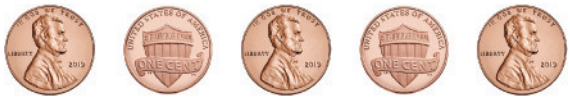	_____¢
6)	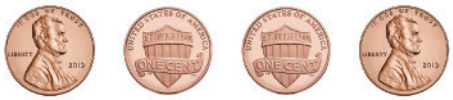	_____¢
7)	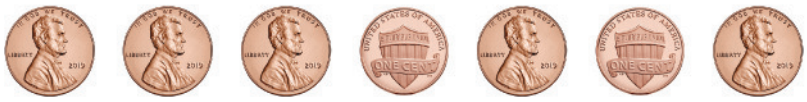	_____¢