Equivalent Coins

Look at each set of coins and check the group that has the same amount.

1)

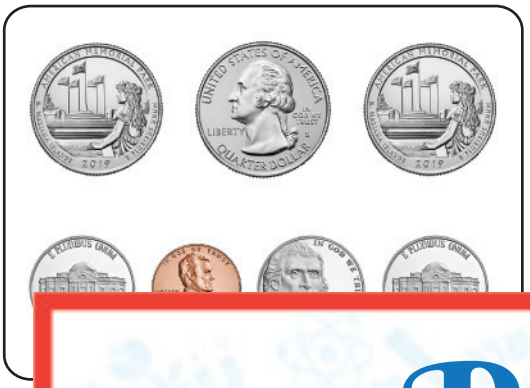

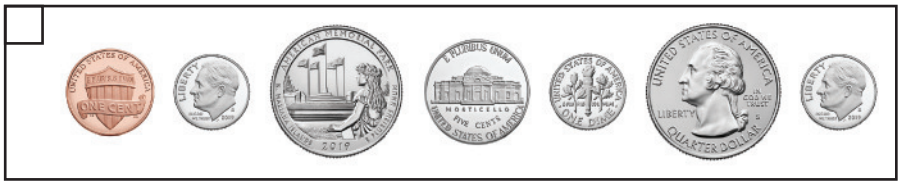

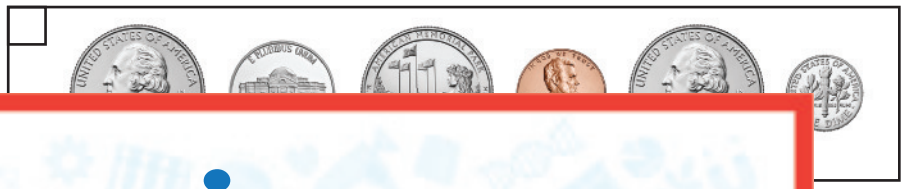

2)

3)

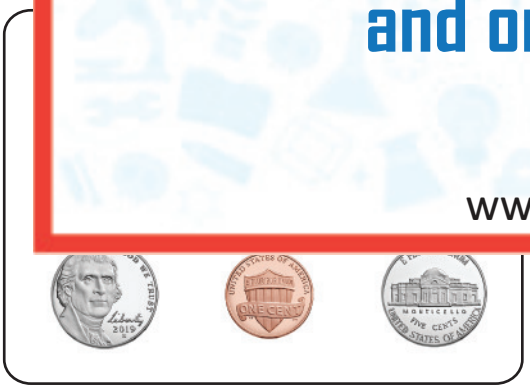

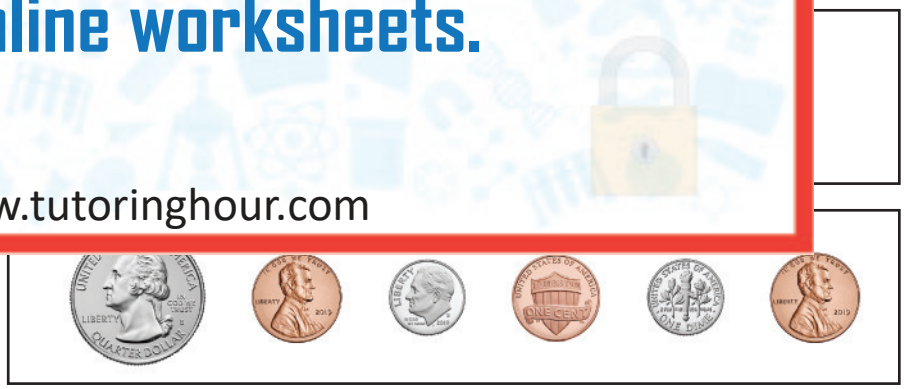

4)

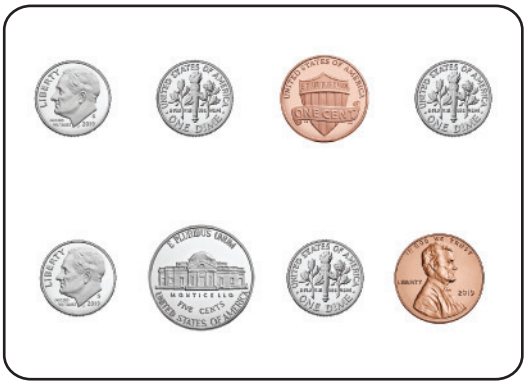

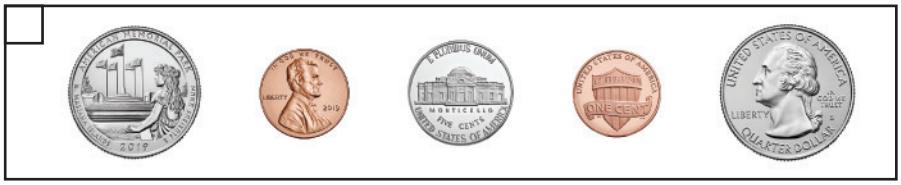

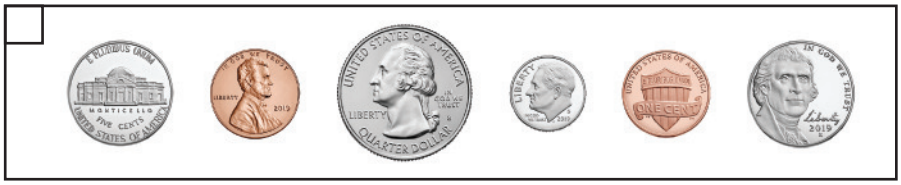

Preview

Become a member to unlock unrestricted access to both printable and online worksheets.

www.tutoringhour.com