Making Change

Calculate the change for each set of items you buy.

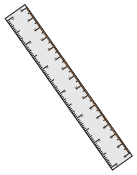	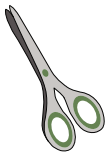	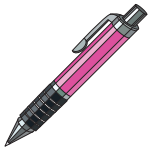	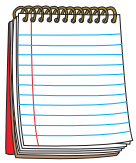	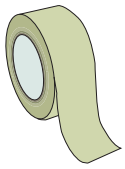	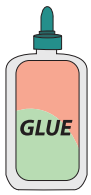
$2.00	$2.85	$1.60	$2.40	$3.25	$3.59

1) 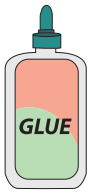 + 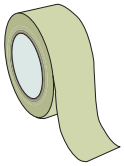 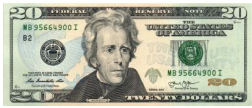 _____

2) 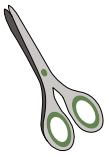 + 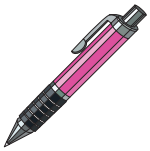 + 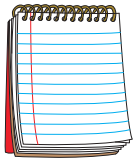 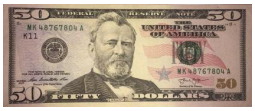 _____

3) 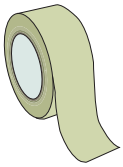 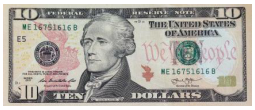 _____

4) 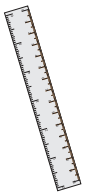 + 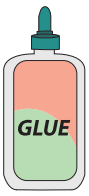 + 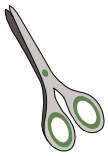 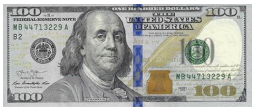 _____

5) 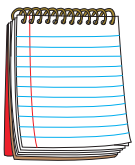 + 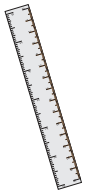 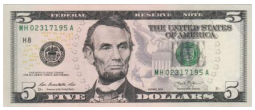 _____