Subtracting Money

Store 1 and Store 2 offer same products at different prices. Compare the prices to determine how much Ruby has saved or lost.

Store 1			Store 2		
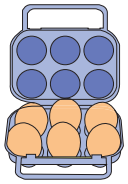 $4.35	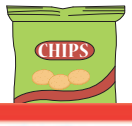	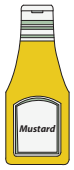 $5.65	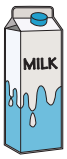 $3.83	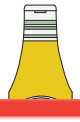	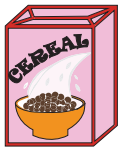 $9.79

Preview

Become a member to unlock unrestricted access to both printable and online worksheets.

www.tutoringhour.com

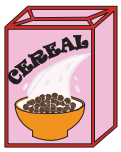	1		
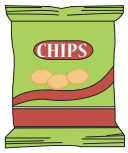	2		
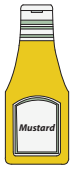	1		