Area Model Multiplication

Find the product in each problem using the area model.

1) 78 × 6 = _____

	70	8
6		

2) 86 × 7 = _____

	80	6
7		

3) 40 × 4 = _____

	40	0
4		

4) 21 × 8 = _____

	20	1
8		

5) 15 × 5 = _____

	10	5
5		

6) 53 × 9 = _____

	50	3
9		