Ordered Pairs

Plot each set of ordered pairs. Join the points, and find the length of the line segment.

1)

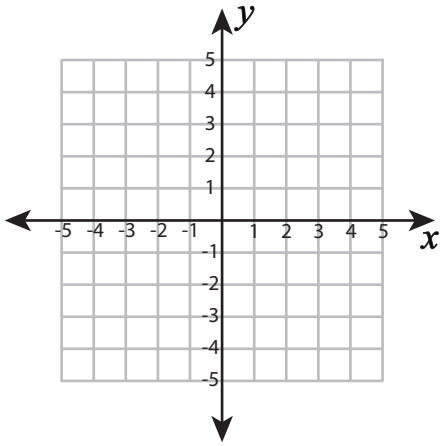

(1, –4) , (2, –4)

Length of the line segment = _____

2)

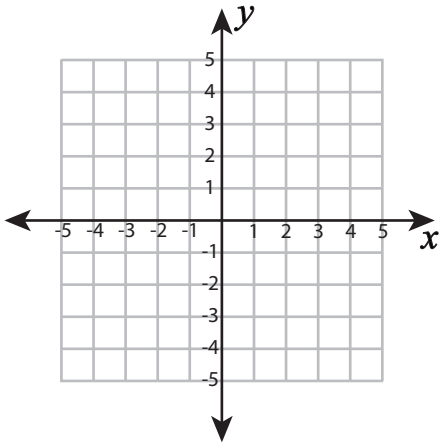

(–5, 4) , (5, 4)

Length of the line segment = _____

3)

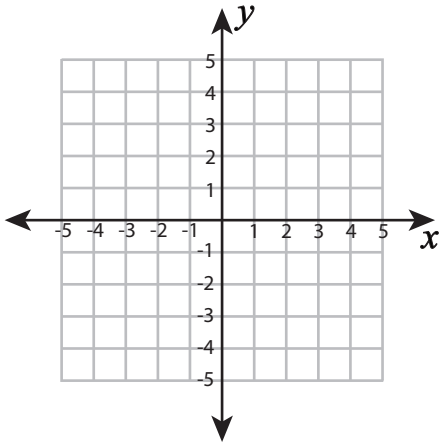

(4, 3) , (4, –1)

Length of the line segment = _____

4) (–3, 0) , (–3, –3)

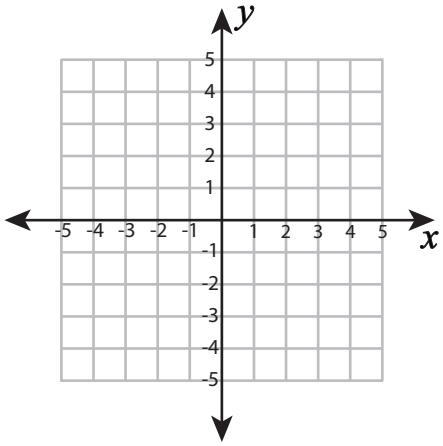

Length of the line segment = _____

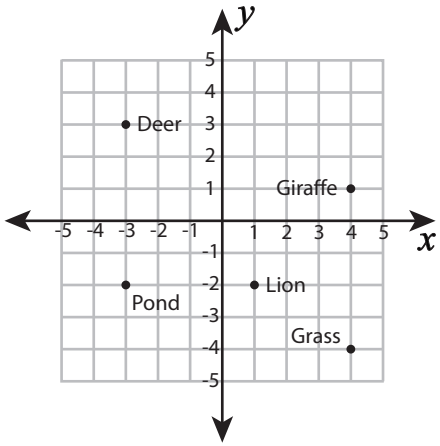

5) How far is the giraffe from the grass? _____

6) Which animal is closer to the pond: the lion or the deer? _____

7) How many units should the deer move to reach the pond? _____