Ordered Pairs

Plot each set of ordered pairs. Join the points, and find the length of the line segment.

1)

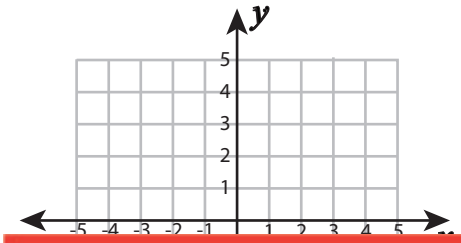

(3, 1) , (–4, 1)

2)

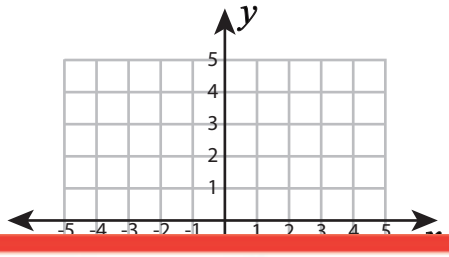

(4, 2) , (4, –3)

Preview

Become a member to unlock unrestricted access to both printable and online worksheets.

www.tutoringhour.com

3)

Length of the line segment = _____

Length of the line segment = _____

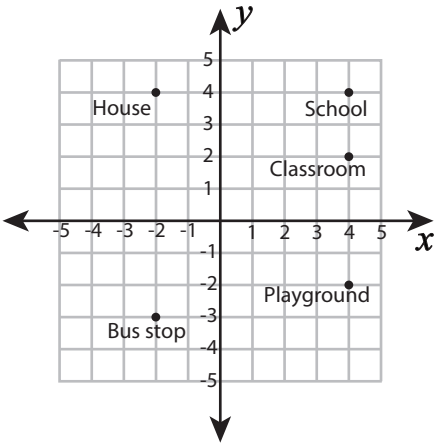

5) How far is the school from the house? _____

6) Which is closer to the house: the school or the bus stop? _____

7) How far is the playground from the classroom? _____