Ordered Pairs

Plot each set of ordered pairs. Join the points, and find the length of the line segment.

1)

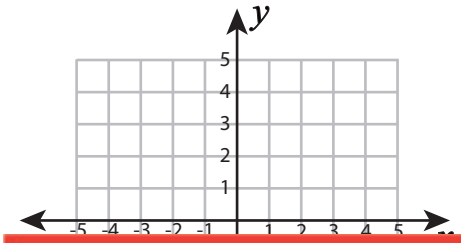

(1, –4) , (2, –4)

2)

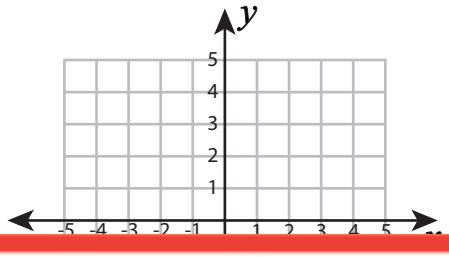

(–5, 4) , (5, 4)

Preview

Become a member to unlock unrestricted access to both printable and online worksheets.

www.tutoringhour.com

3)

Length of the line segment = _____

Length of the line segment = _____

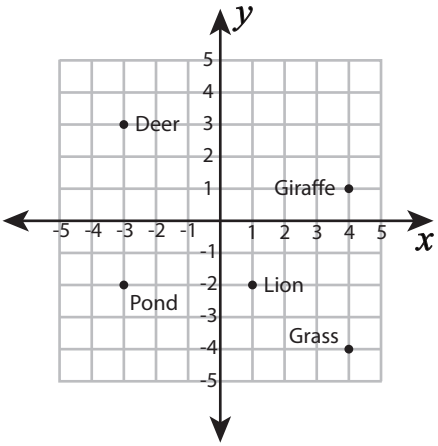

5) How far is the giraffe from the grass? _____

6) Which animal is closer to the pond: the lion or the deer? _____

7) How many units should the deer move to reach the pond? _____