Shape Patterns

A) Circle the shape that comes next.

1)

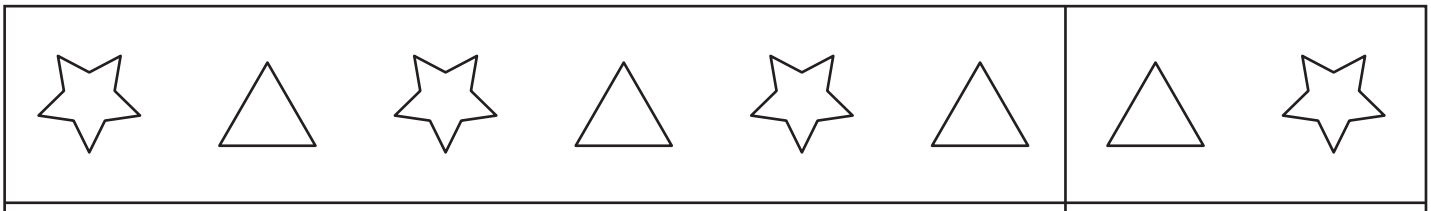

2)

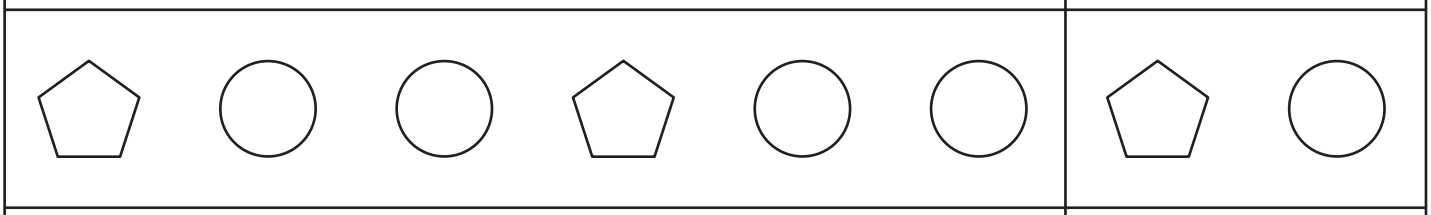

3)

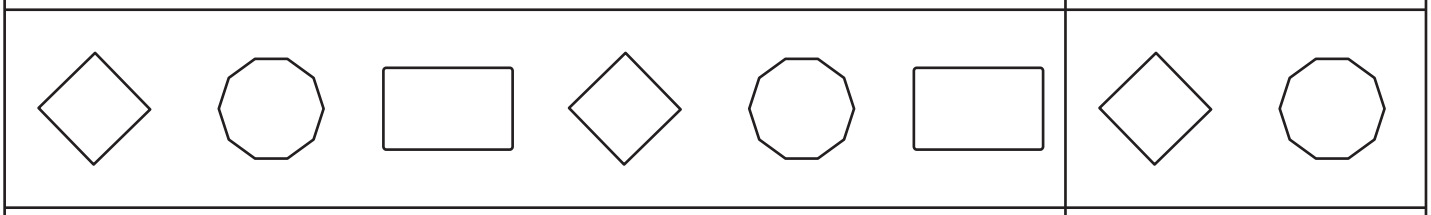

4)

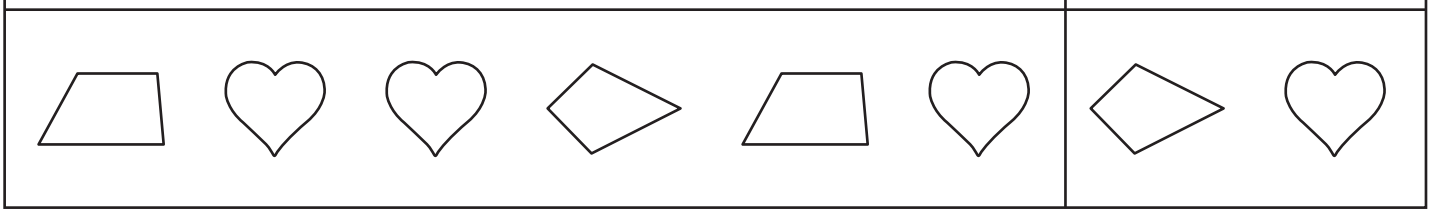

B) Complete each shape pattern.

1)

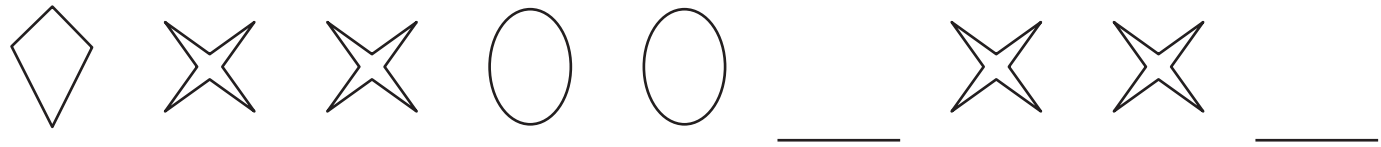

2)

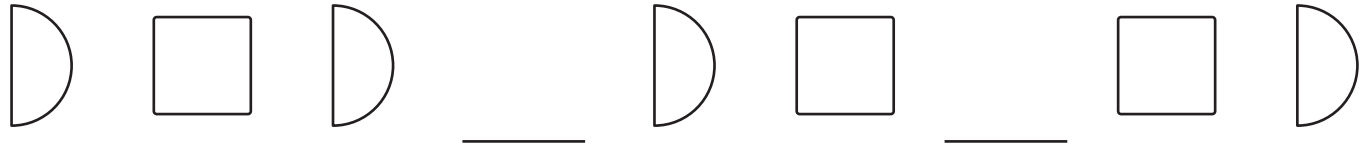

3)

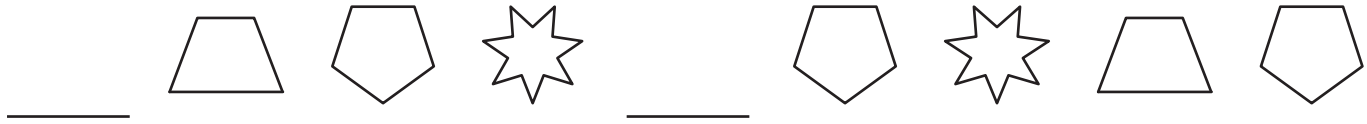

4)

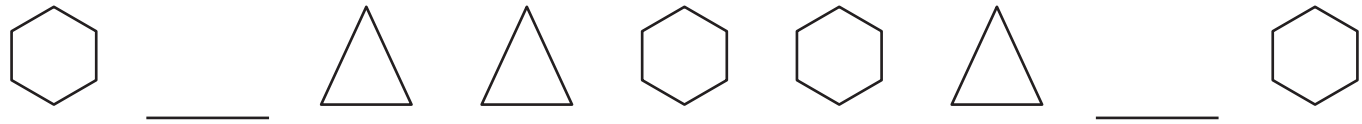

Shape Patterns

Answer Key

A) Circle the shape that comes next.

1)

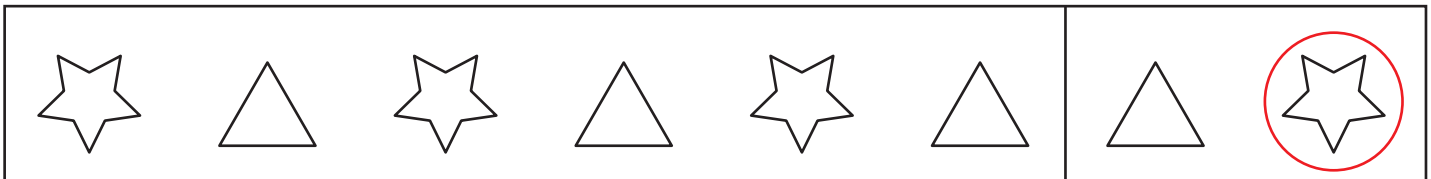

2)

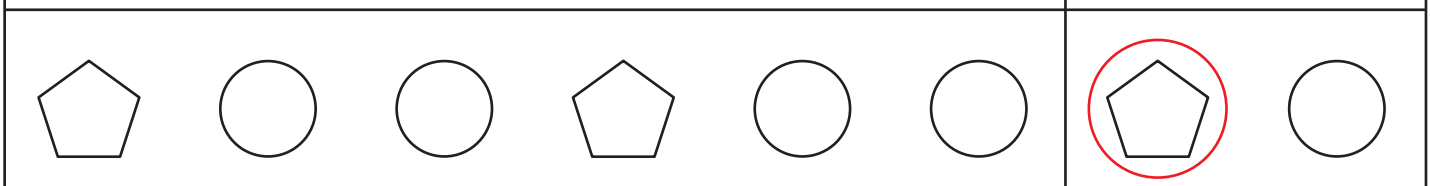

3)

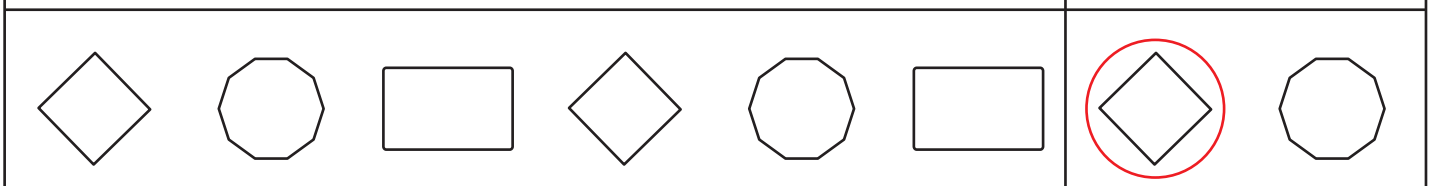

4)

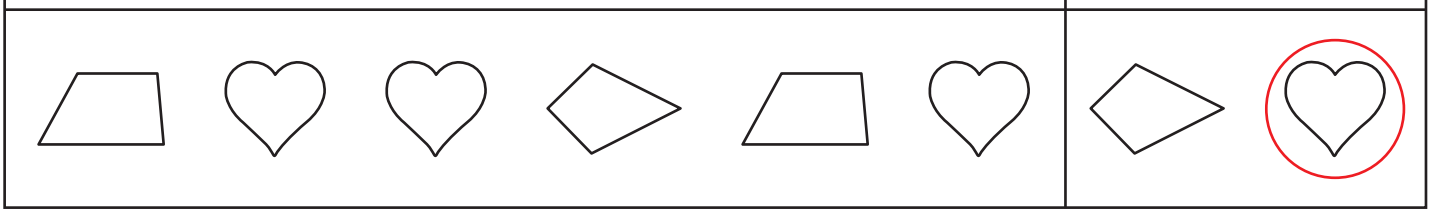

B) Complete each shape pattern.

1)

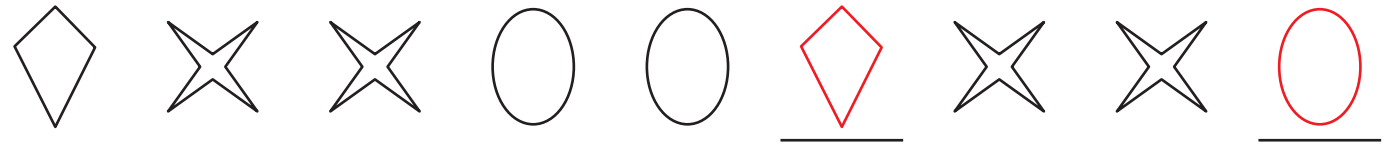

2)

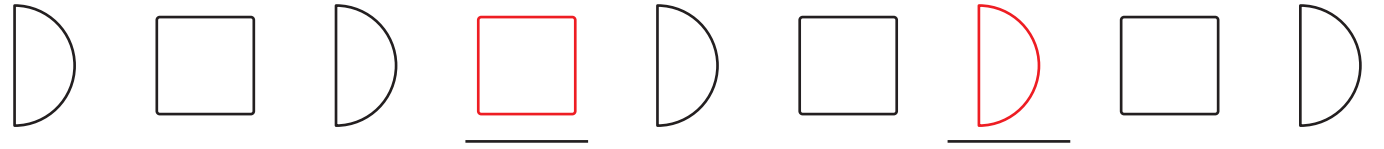

3)

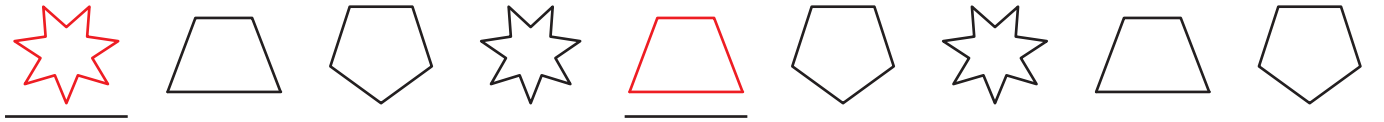

4)

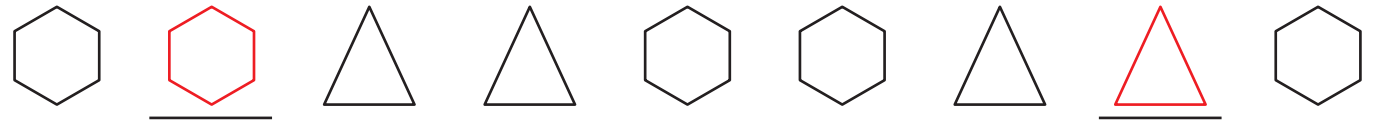