# Shape Patterns

## A) Circle the shape that comes next.

1)

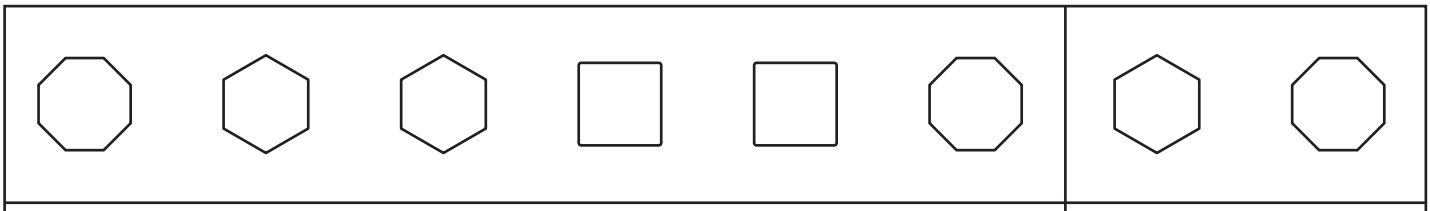

2)

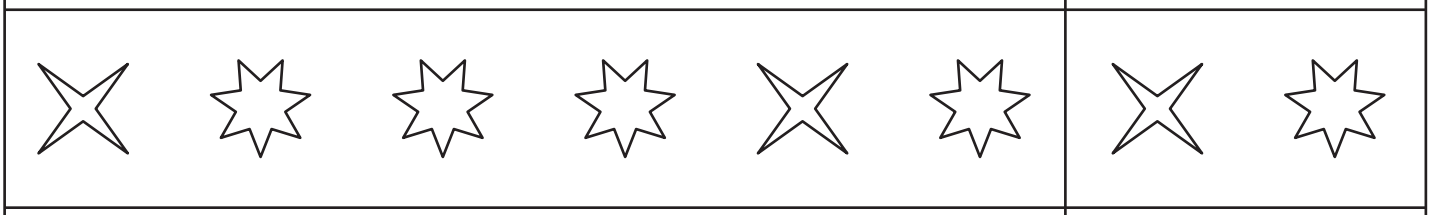

3)

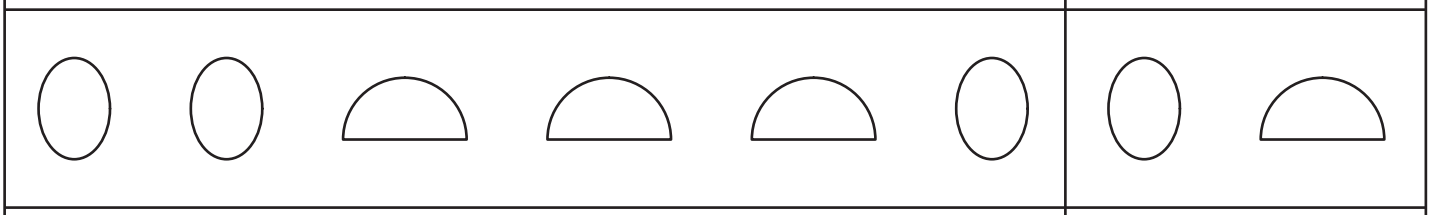

4)

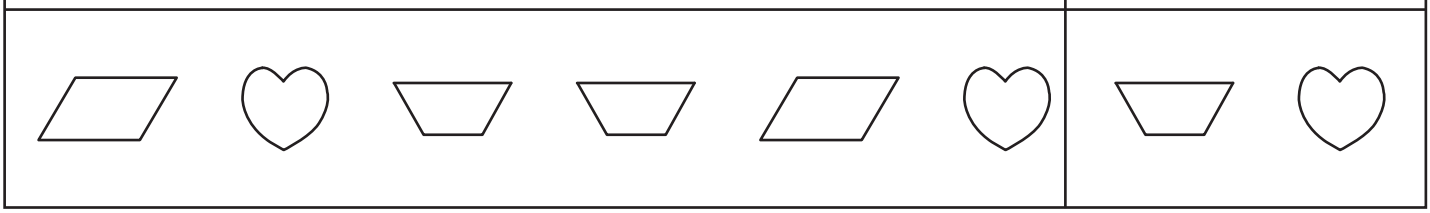

## B) Complete each shape pattern.

1)

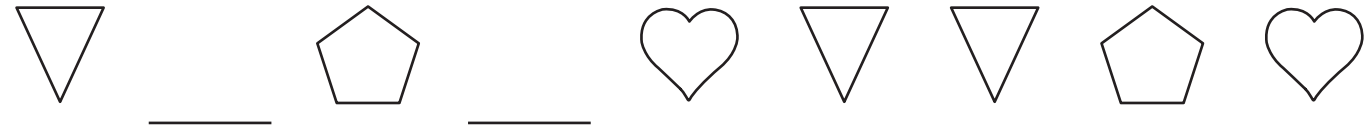

2)

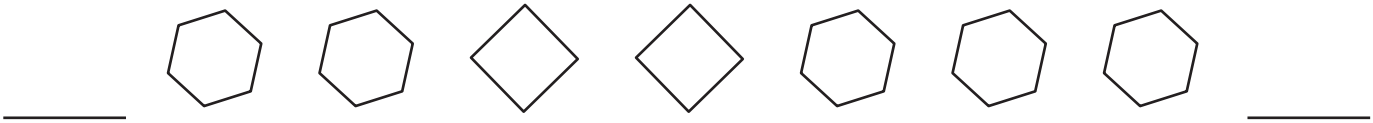

3)

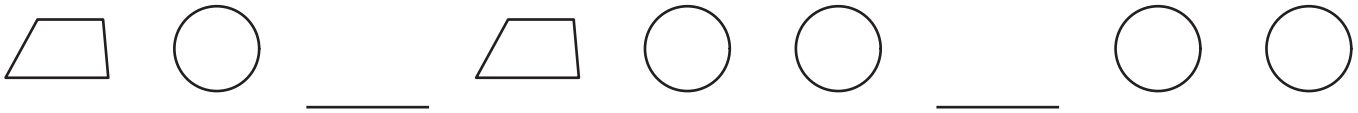

4)

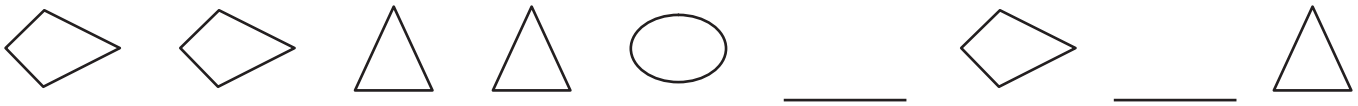