Finding the Diameter Using the Circumference

Find the diameter of each circle using the given circumference. Round your answer to the nearest tenth. (Use 3.14 for π.)

1)

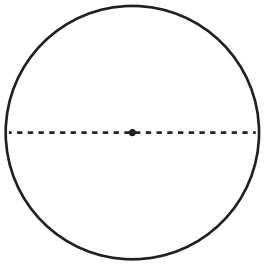

Circumference: 43.9 in

2)

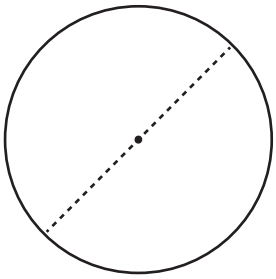

Circumference: 25 ft

3)

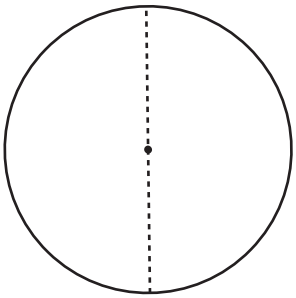

Circumference: 64.2 yd

4)

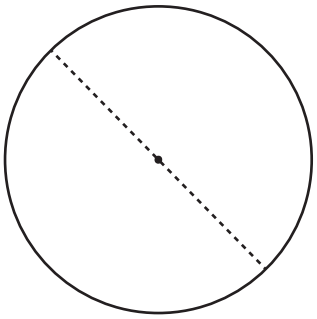

Circumference: 120 yd

5)

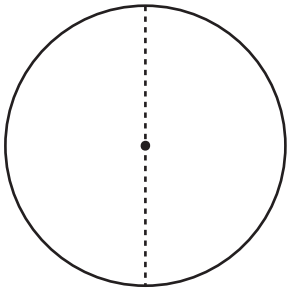

Circumference: 98.7 in

6)

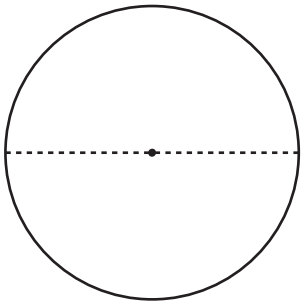

Circumference: 78.5 ft

7)

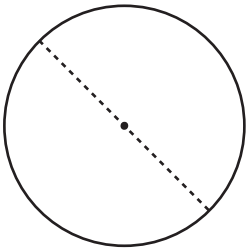

Circumference: 12.6 ft

8)

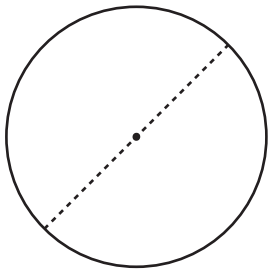

Circumference: 57 yd

9)

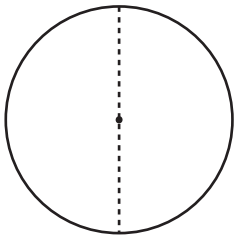

Circumference: 29.8 in