Perimeter of a Polygon

Find the perimeter of each regular polygon.

1)

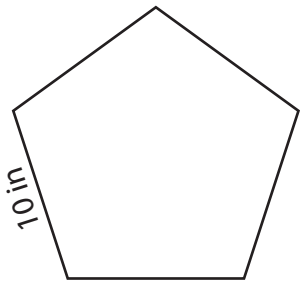

Perimeter = _____

2)

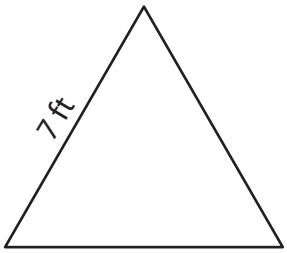

Perimeter = _____

3)

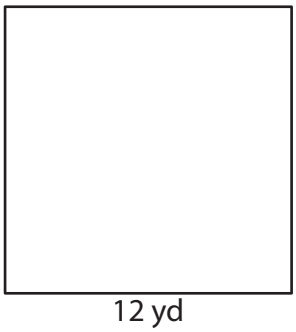

Perimeter = _____

4)

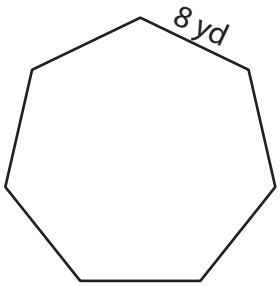

Perimeter = _____

5)

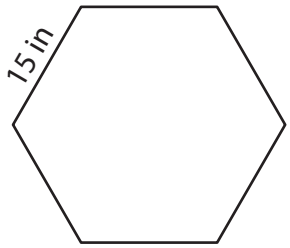

Perimeter = _____

6)

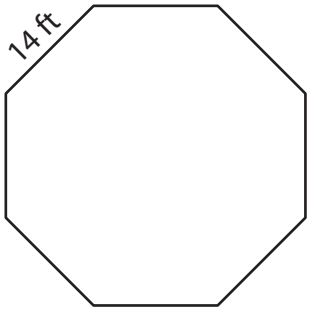

Perimeter = _____

7)

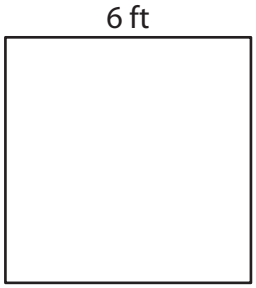

Perimeter = _____

8)

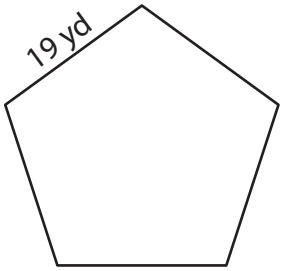

Perimeter = _____

9)

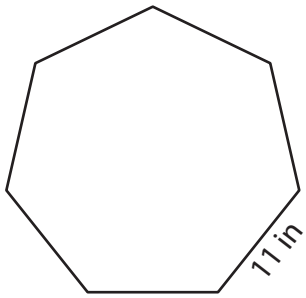

Perimeter = _____

Perimeter of a Polygon

Answer key

Find the perimeter of each regular polygon.

1)

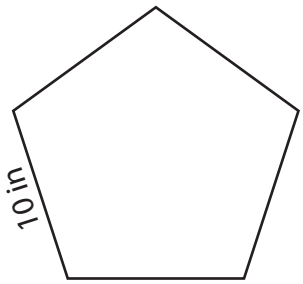

Perimeter = 50 in

2)

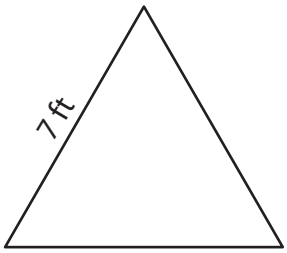

Perimeter = 21 ft

3)

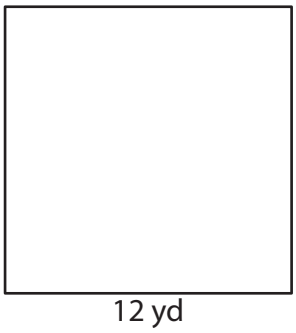

Perimeter = 48 yd

4)

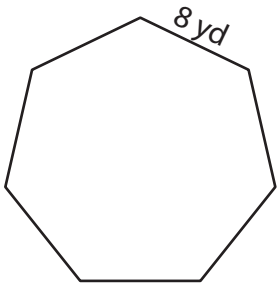

Perimeter = 56 yd

5)

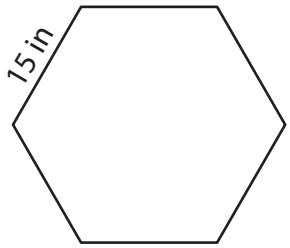

Perimeter = 90 in

6)

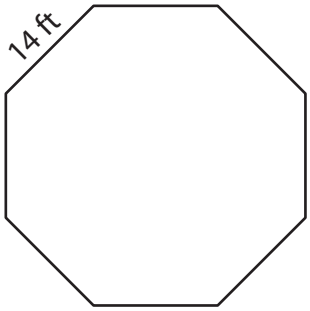

Perimeter = 112 ft

7)

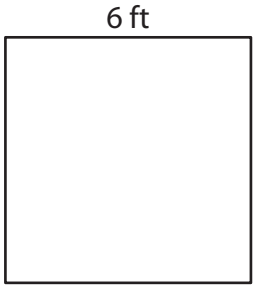

Perimeter = 24 ft

8)

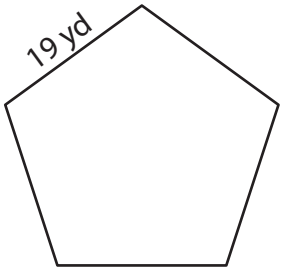

Perimeter = 95 yd

9)

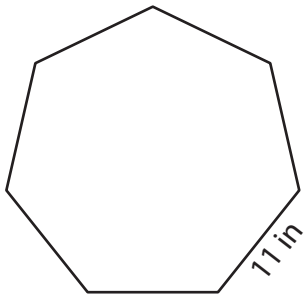

Perimeter = 77 in